Concordia University
Engineering and Computer Science

MECH 211 – Mechanical Engineering Drawing

François Tardy

Credits: 3.5

Lecture 2

Université Concordia University

Lecture Content

- Drawing instruments and practices.
- Graphic constructions; more during the tutorial period.
- Computer Aided Design (CAD) Tools:
  - CAD comprehensive tools
  - Demonstration on AutoCAD

Assignments

- This week you will begin to solve assignments (there are 10 sets of 4 problems selected form the textbook).
- Attempt to solve the assignments using AutoCAD during tutorials.
- Once at home, you have to re-solve the problems using paper and drawing instruments.
- Pay attention to the neatness of the drawing.
- Submit the hard copy during the tutorial.

Drawing Instruments

- Depending on the practice condition.
- Basic representations performed with freehand style.
- Sketching requires paper and pencils.
- To-scale sketching requires drafting tools.
- Component design – CAD tools:
  - Changes can be made quickly
  - Solid models are created
  - Analysis is carried out with minimal effort
  - Portable

Drafting Tools

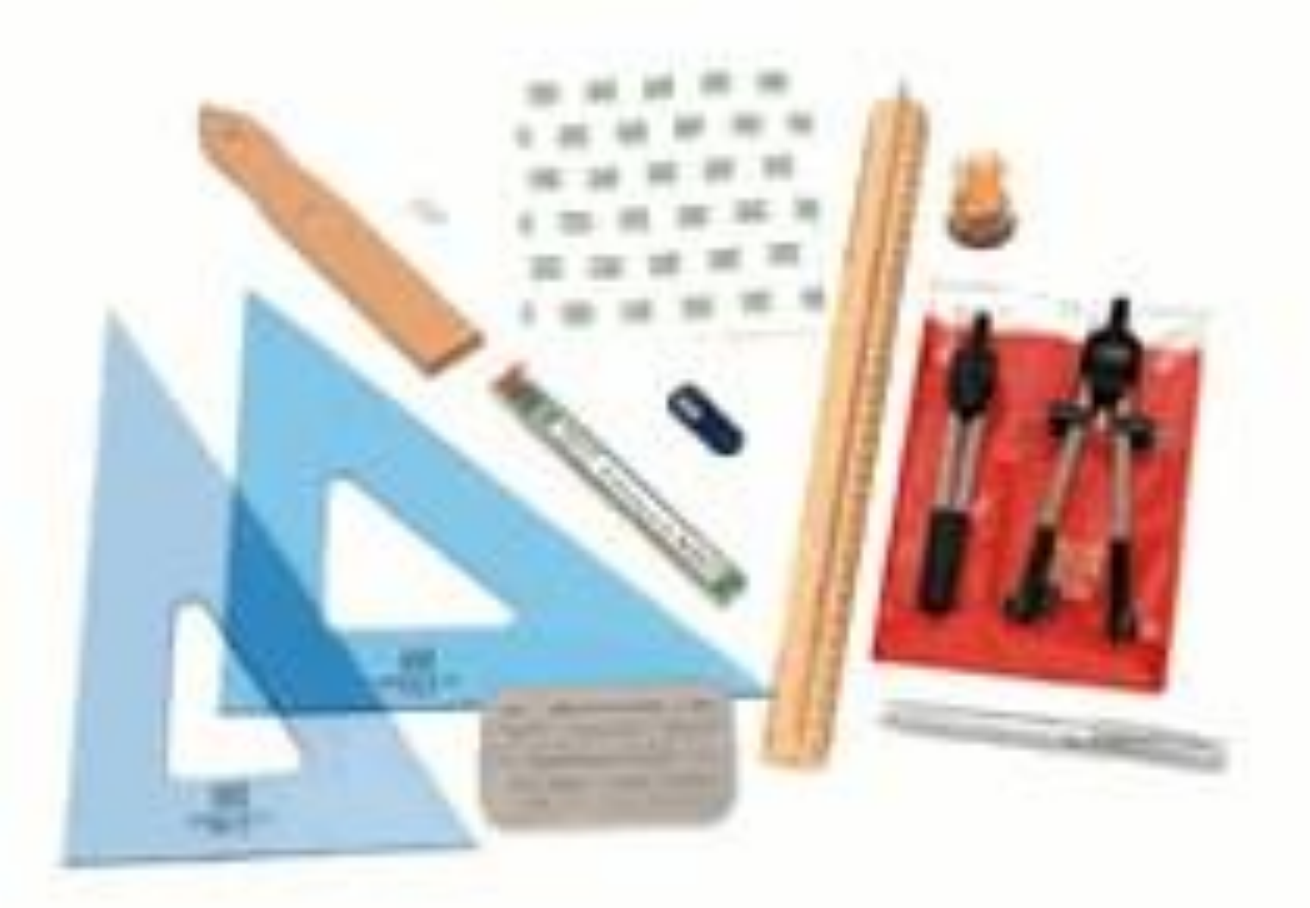

Engineering drafting tools

Parallel Rulers

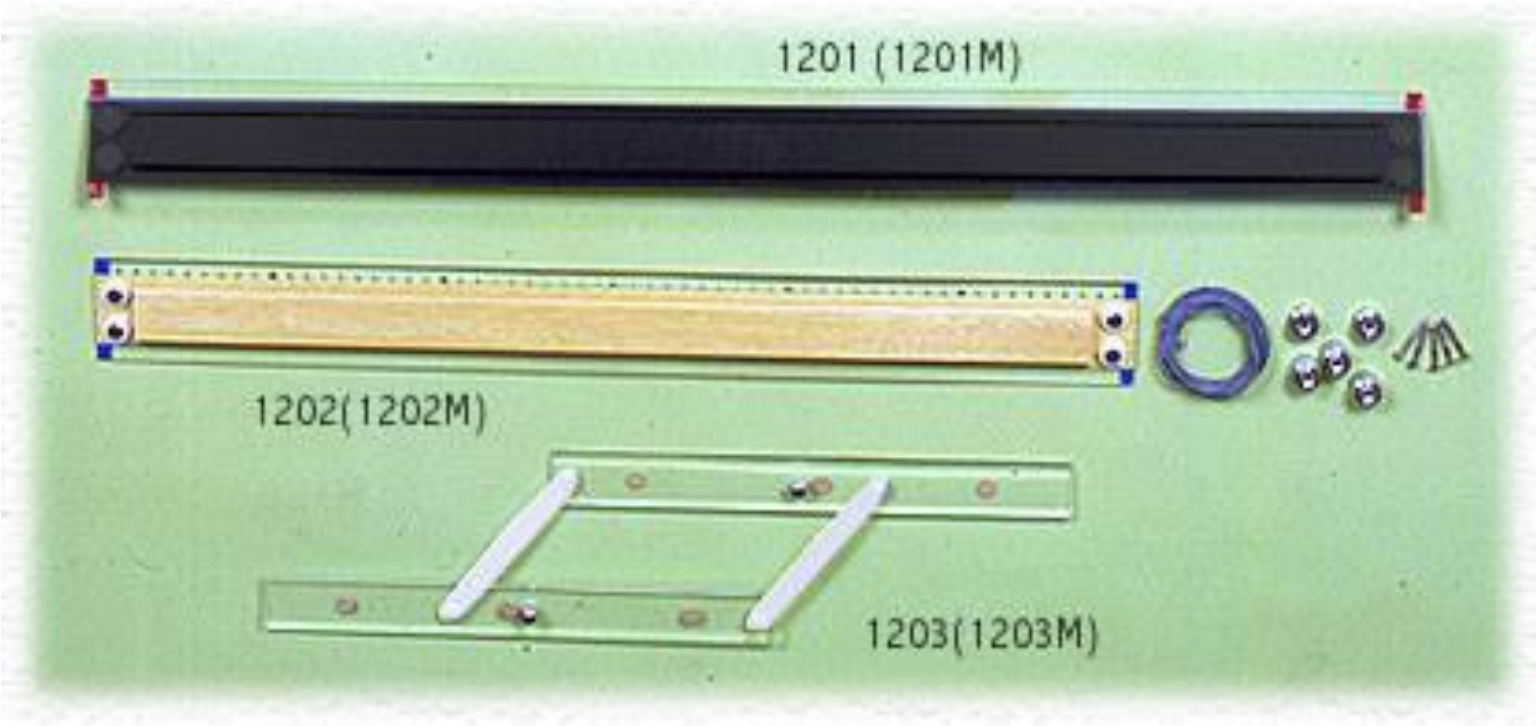

- Used to draw straight lines,
- Provide support to squares for lining (hatching).

Squares (45º, 30º/60º)

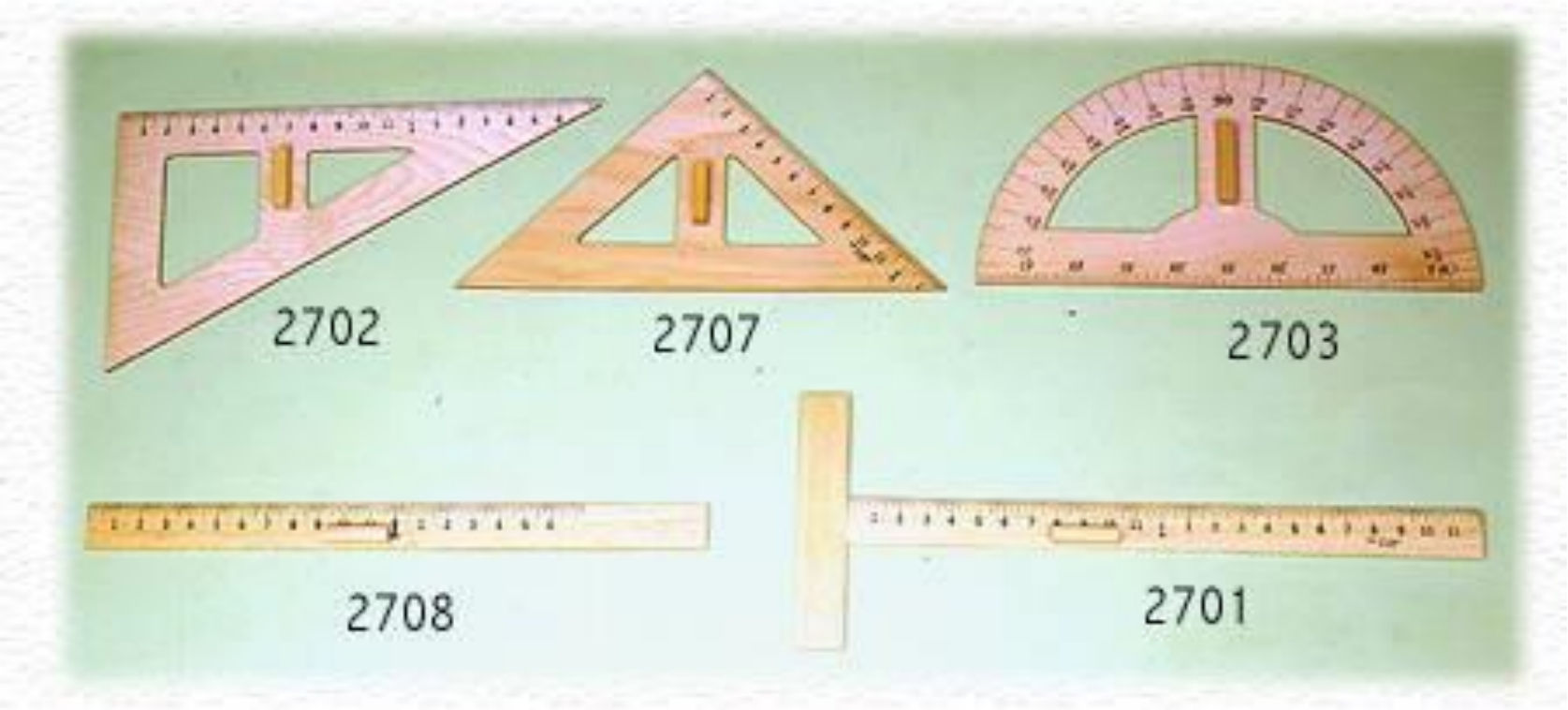

- Draws straight perpendicular lines,
- Draws parallel lines to a specific direction,
- Essential tools for making accurate draft drawings.

Compasses, dividers

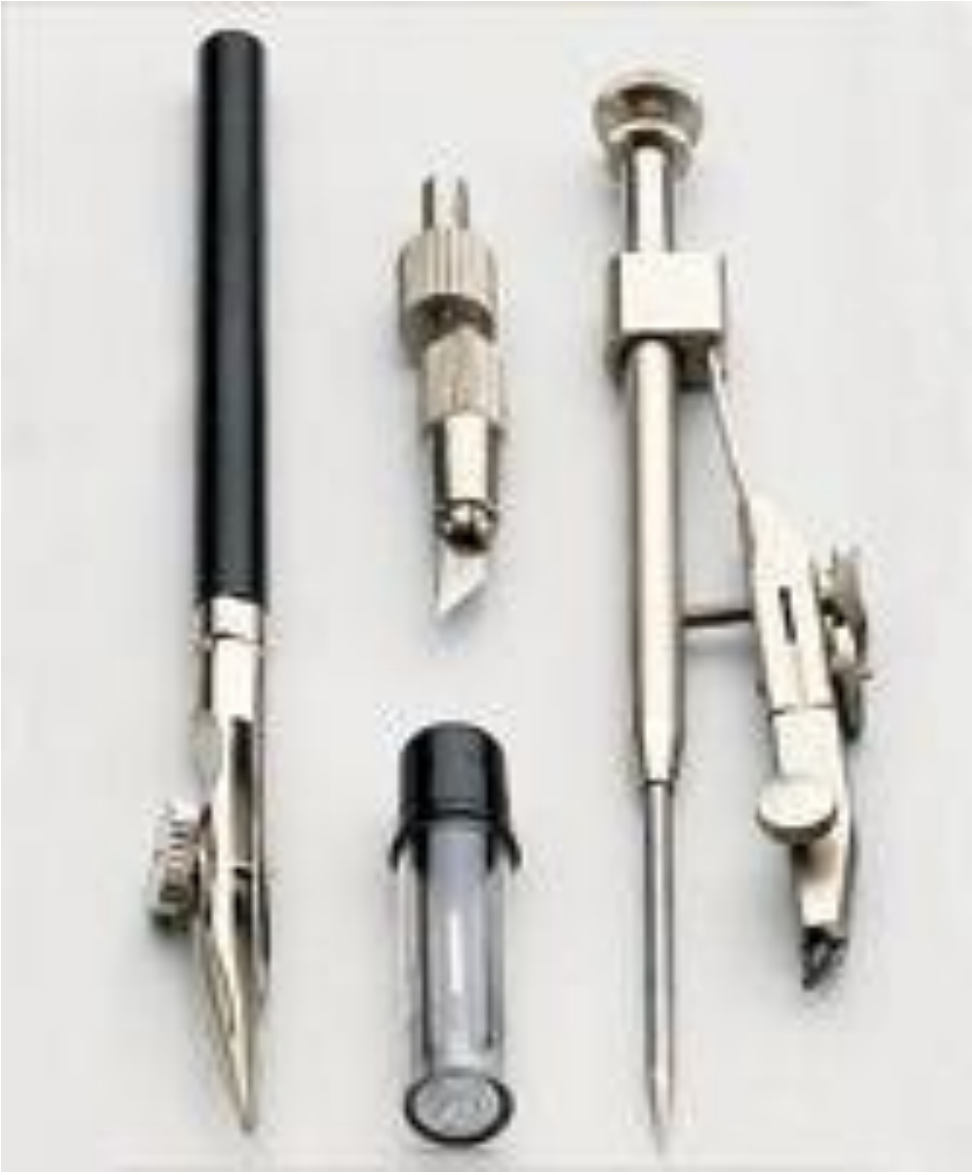

Used to draw circles and arcs.

Used to perform geometric constructions: divisions, measurements, copying of dimensions.

Used to draw specific angles:

30º, 60º, 45º, 90º

Protractors, T-Squares, Splines

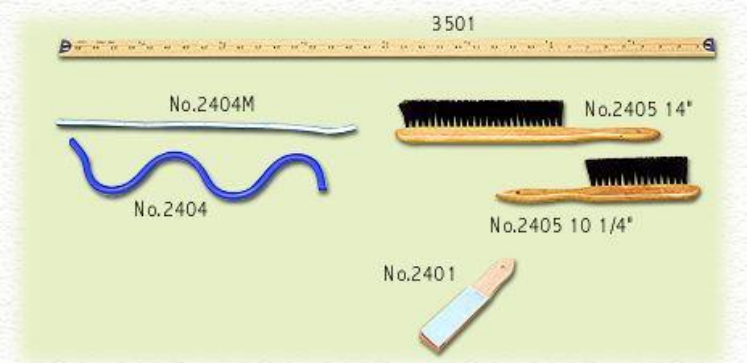

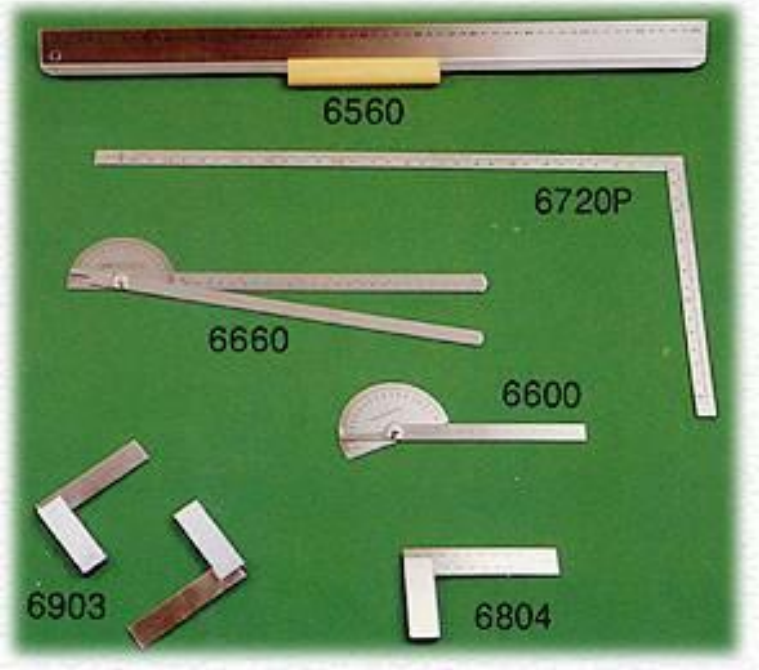

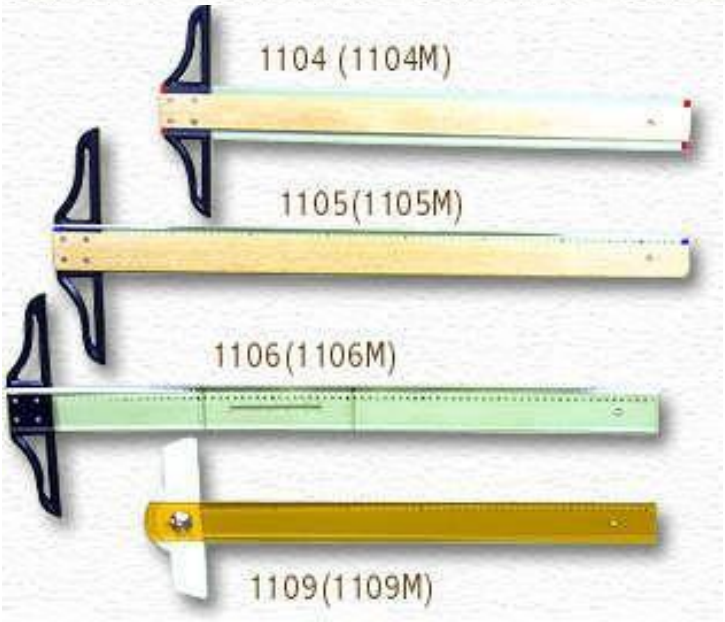

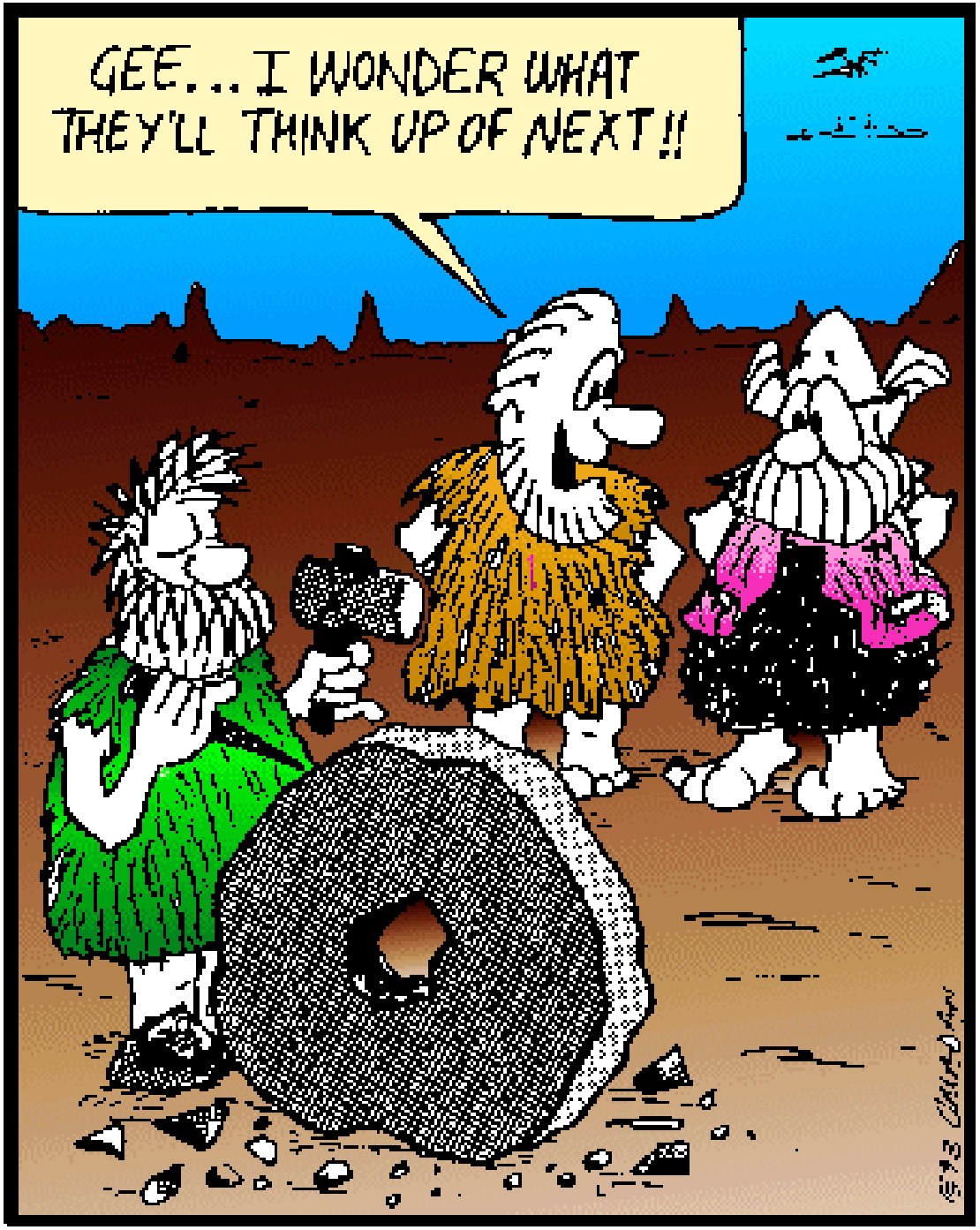

Measure angles, maintain a fixed direction, connect two lines by a curve.

©1993, Vikram Madan, All Rights reserved

Drawing helps to think in 3D

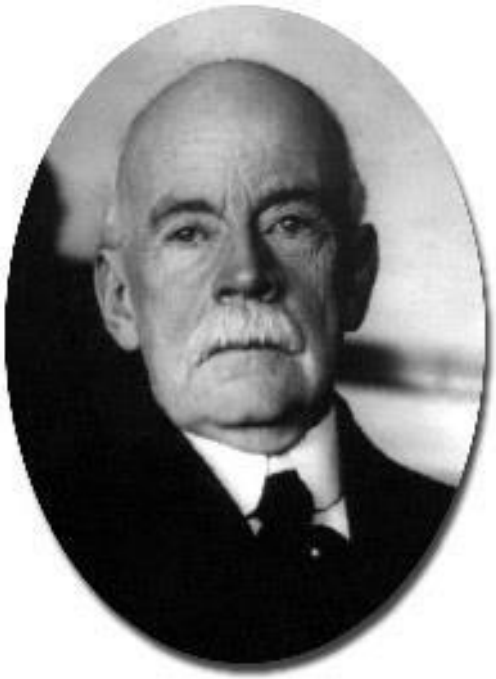

"Everything that can be invented has been invented."

Quote attributed to commissioner Charles H. Duell, Director of the US Patents Office, 1899.

Why learn to use drafting tools?

- CAD Tools are not easily available – powerful computers and software are required.
- Enhances the designer's capability to perform better quality free hand sketching.
- Some jobs could be more easily done by using graphics tools.
- Hand drawing is another skill that the designer must acquire.

Why learn to do free-hand sketching?

- Ideation, conceptual proofing and technical dialogue all require free-sketching abilities.
- Often, initial conceptual sketches are carried out outside an office.
- Added skills for designers.

Free hand sketching

- Make a sketch without rulers, triangles or compasses: only by free hand.
- Include all the needed information within the sketch in order to convey or understand when reviewing an idea.
- Free hand sketching is associated with the ideation – the initial stage of creation of a new product

Free hand sketching

Example

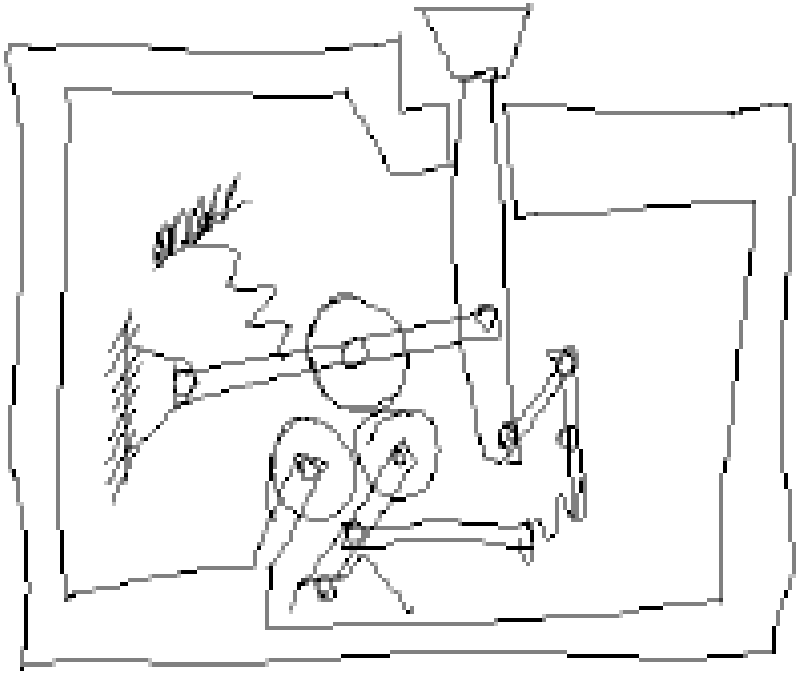

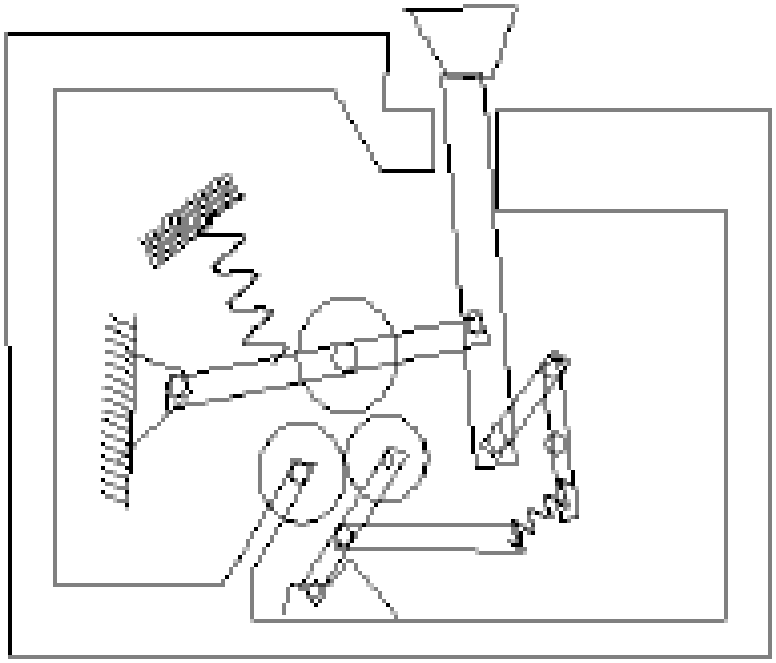

Free hand sketching

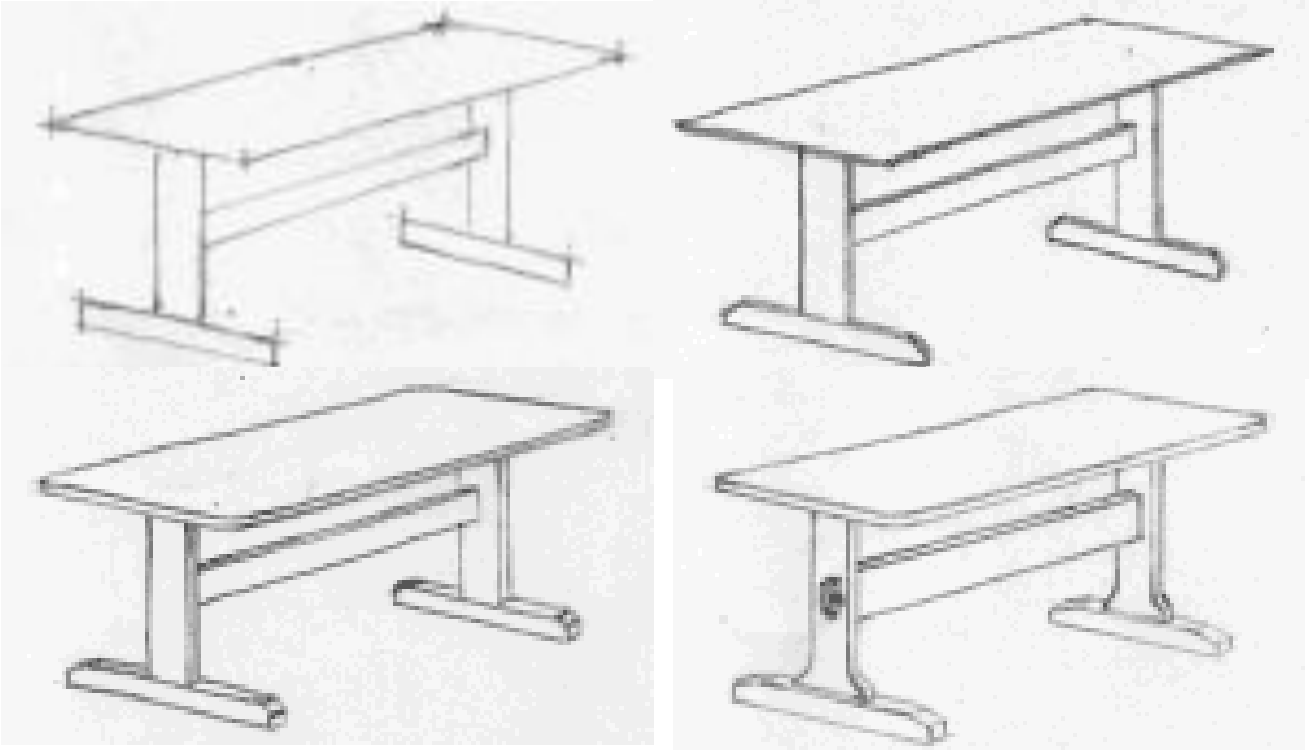

Different sketches could be made for various level of detail.

Free hand sketching

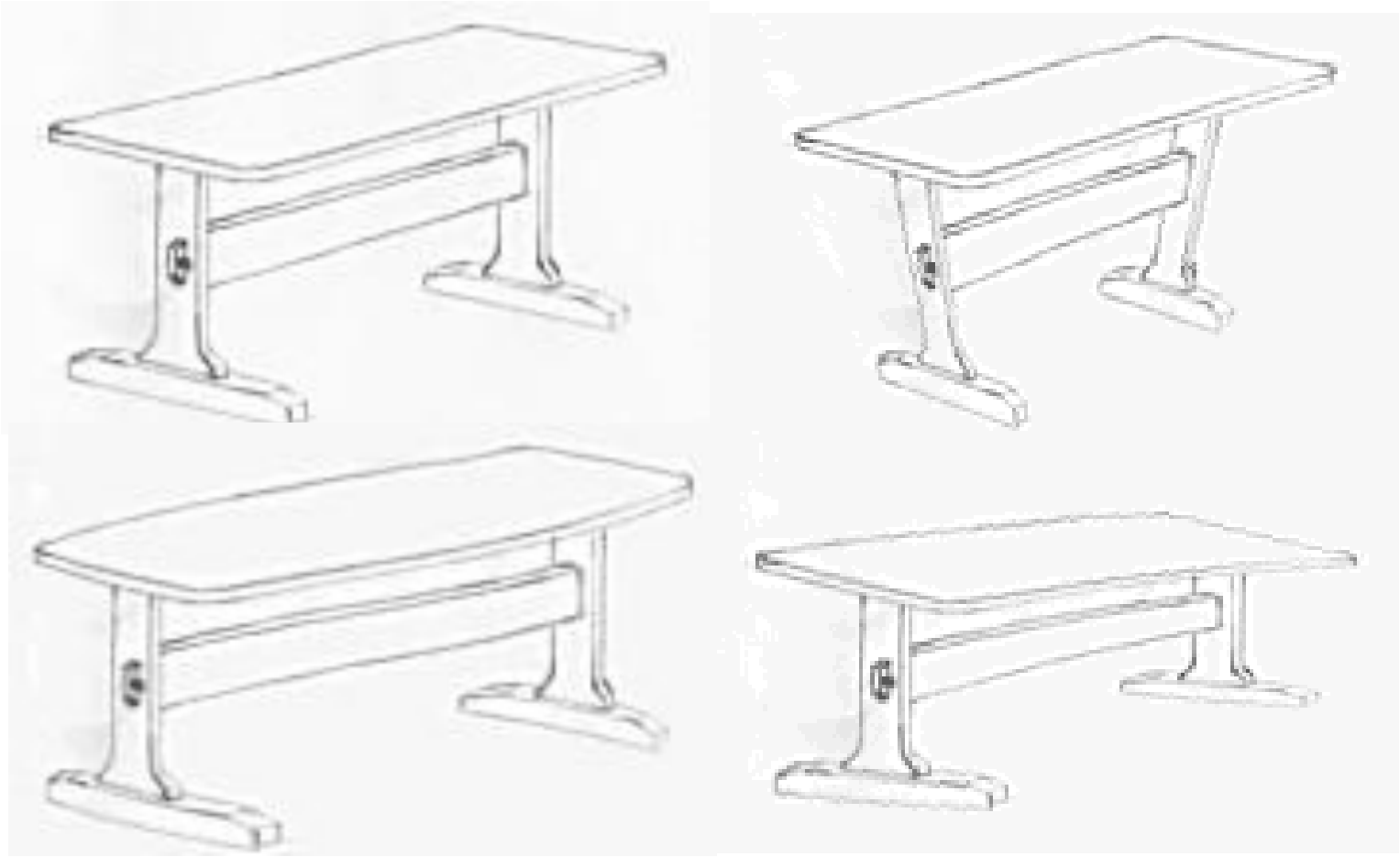

Projection type is also important.

Freehand sketching

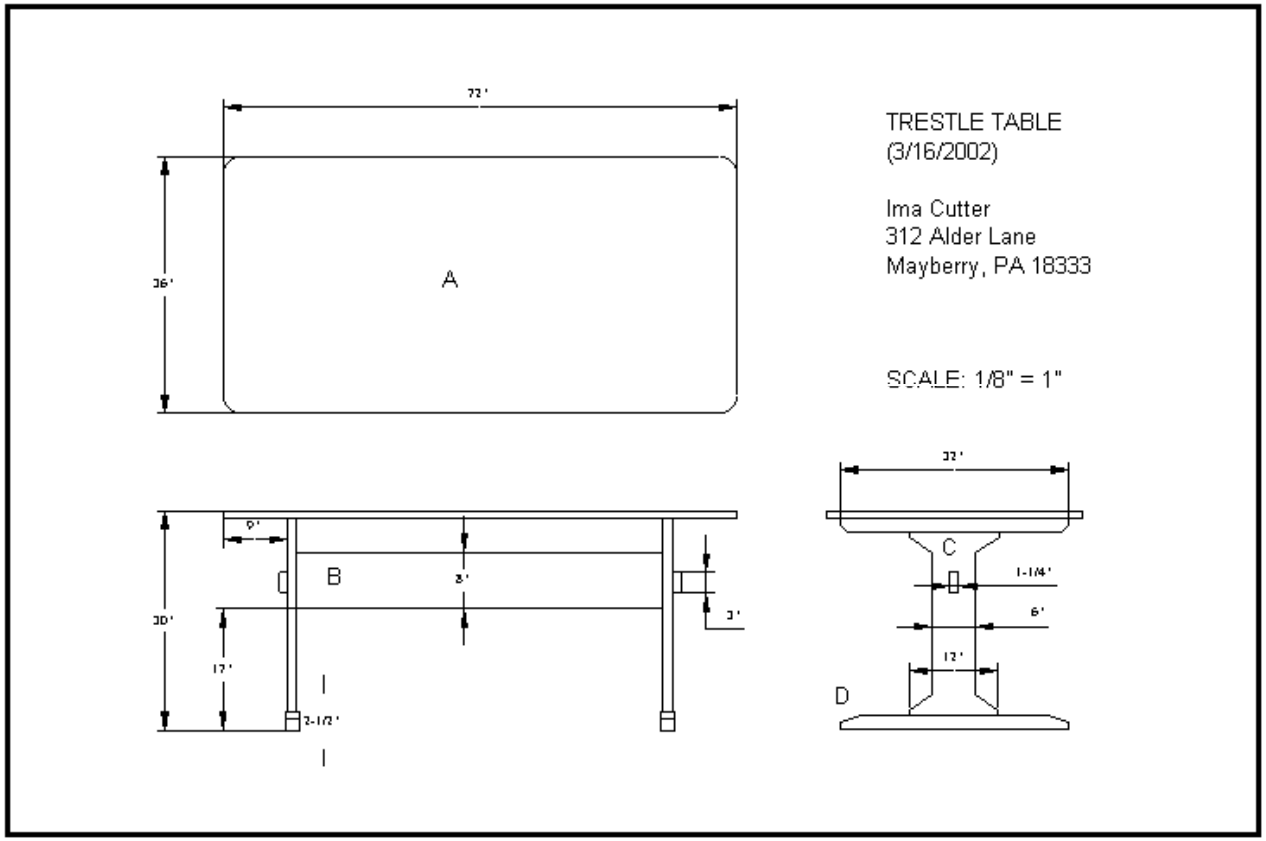

The ultimate objective – the working drawing production.

Freehand sketching

- How do we practice it?
- Select objects that you could sketch for various levels of detailing – and DRAW THEM!
- Try to represent one of your ideas on a new product (say, a car, a boat, an airplane, etc.). After production, ask one of your colleagues to have a look and tell you what he understands out from your sketch

Graphic constructions

EXAMPLES: Making use of the drawing tools only, draw:

- Line perpendicular to a segment passing through the middle point
- Bisection line of an angle
- Tri-section lines of a 90° angle
- A hexagon inscribed into a given circle
- A point on a segment that divides the line in a given ratio

Graphic Construction Example

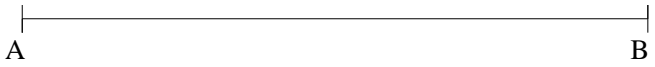

Graphic Construction Example

Given the segment AB, draw a line perpendicular to the direction AB passing through the middle of the segment AB.

Given the segment AB, draw a line perpendicular to the direction AB passing through the middle of the segment AB.

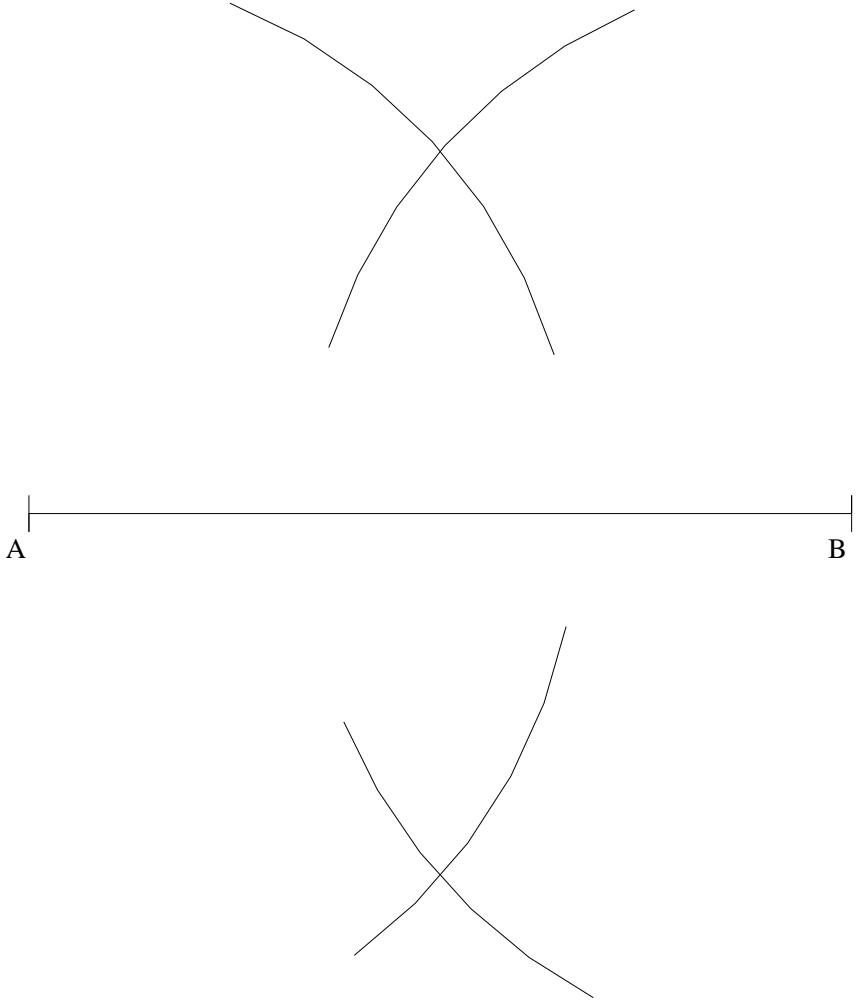

Graphic Construction Example

With the compasses in the point A and B respectively and opened larger than half the segment, draw two arcs, one above, one below the segment.

Maintain the opening of the compasses while moving the center from one point to the other.

Given the segment AB, draw a line perpendicular to the direction AB passing through the middle of the segment AB.

With the compasses in the point A and B respectively and opened larger than half the segment, draw two arcs, one above, one below the segment.

Maintain the opening of the compasses while moving the center from one point to the other.

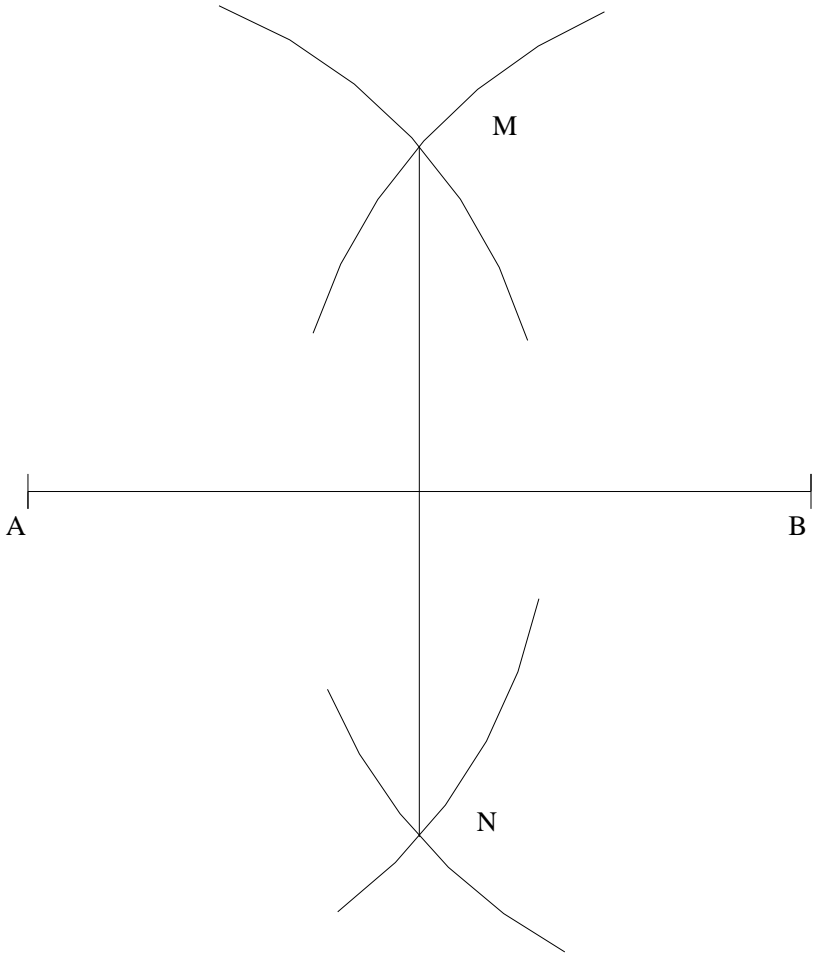

Graphic Construction Example

The segment MN is the line that is asked for.

Given the segment AB, draw a line perpendicular to the direction AB passing through the middle of the segment AB.

With the compasses in the point A and B respectively and opened larger than half the segment, draw two arcs, one above, one below the segment.

Maintain the opening of the compasses while moving the center from one point to the other.

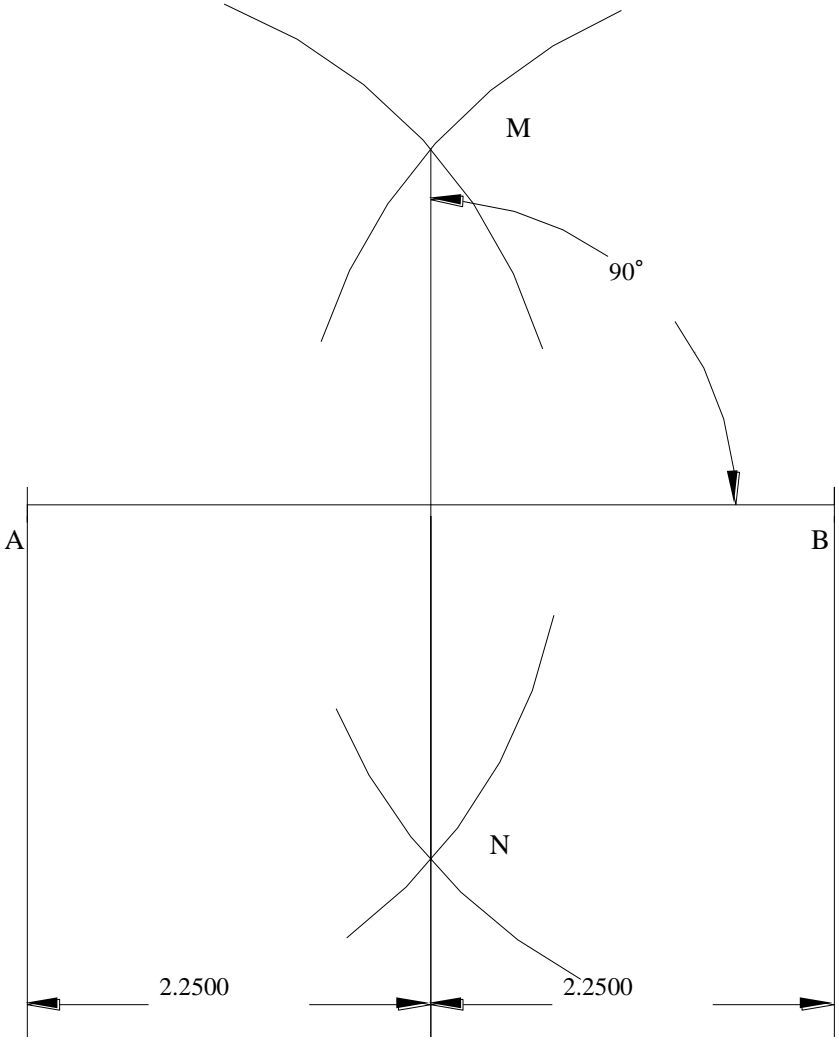

Graphic Construction Example 2

Segment MN is the desired line.

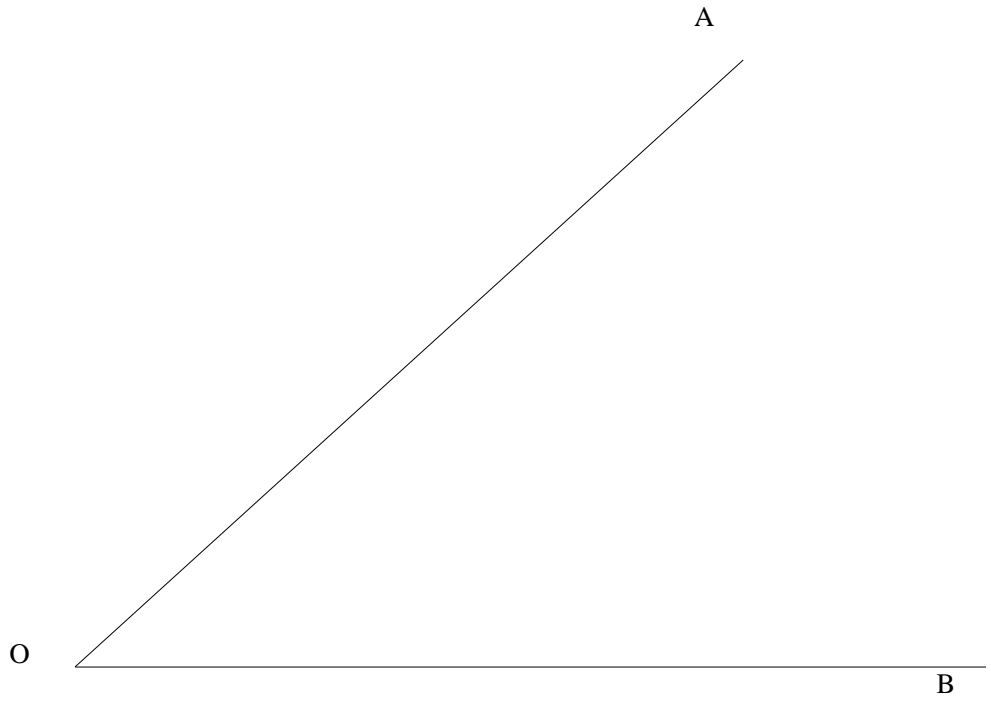

Graphic Construction Example 2

Given an angle, find the line that passes through point O and divides the angle in two equal parts.

Given an angle, find the line that passes through point O and divides the angle in two equal parts.

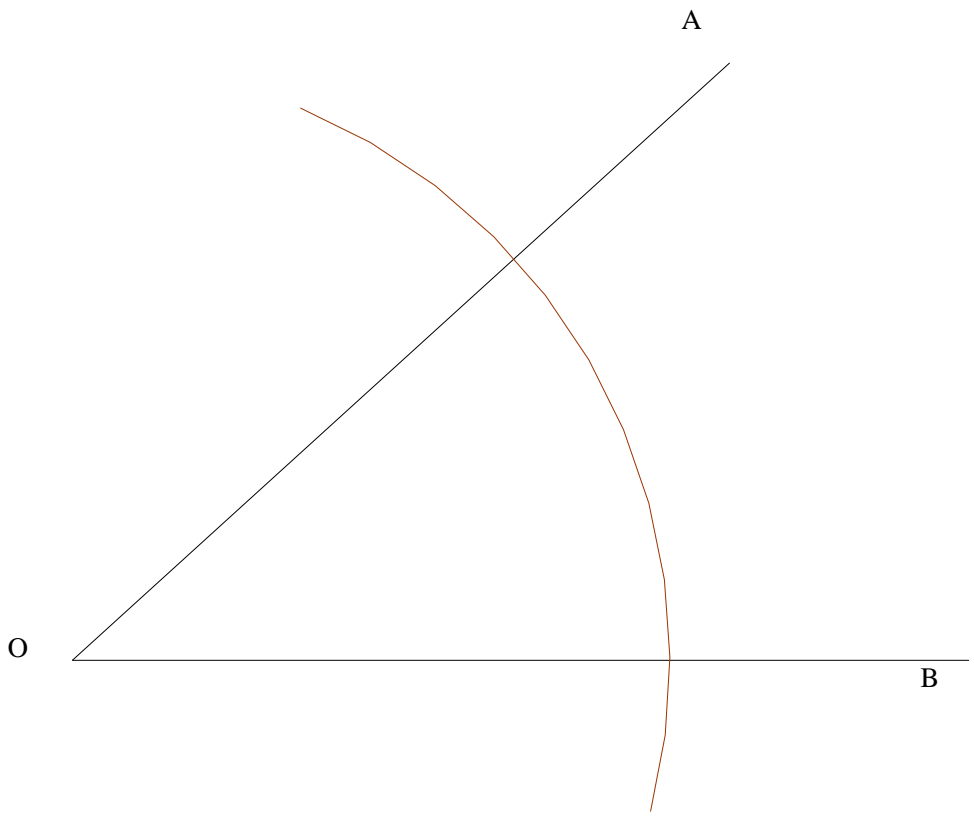

Graphic Construction Example 2

With a convenient opening in the compass, draw an arc with the centre in O and that intersects both OA and OB.

Given an angle, find the line that passes through point O and divides the angle in two equal parts.

With a convenient opening in the compass, draw an arc with the centre in O and that intersects both OA and OB.

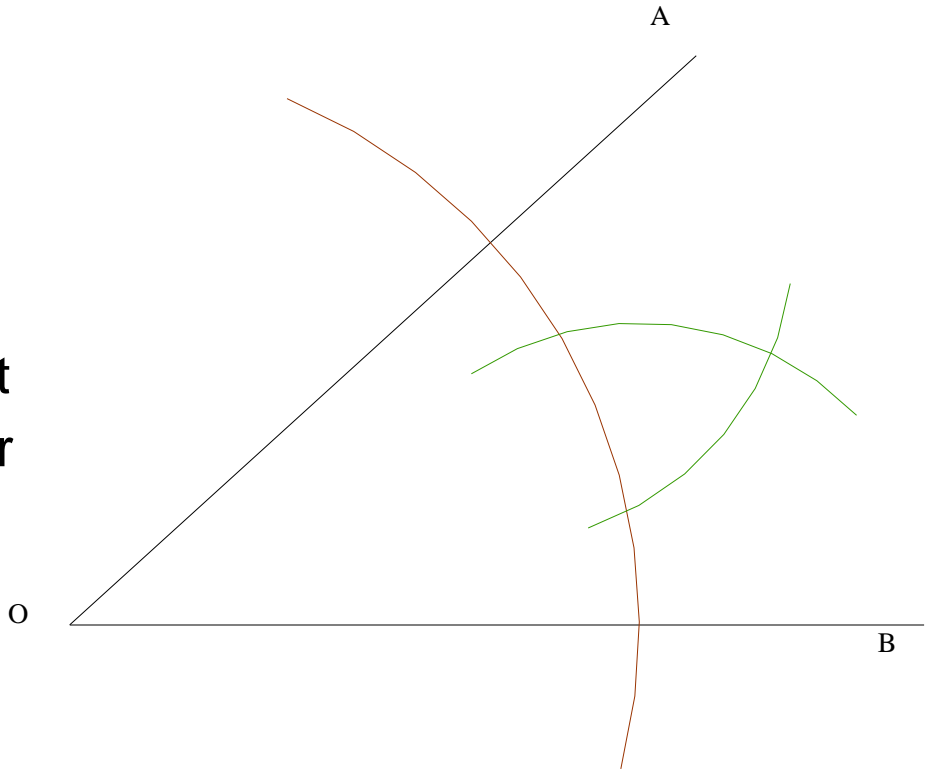

Graphic Construction Example 2

With same or another convenient opening in the compasses, larger than half of the core of the arc, draw two arcs with the centres located in the previous point of intersection.

Given an angle, find the line that passes through point O and divides the angle in two equal parts.

With a convenient opening in the compass, draw an arc with the centre in O and that intersects both OA and OB.

With same or another convenient opening in the compasses, larger than half of the core of the arc, draw two arcs with the centres located in the previous point of intersection.

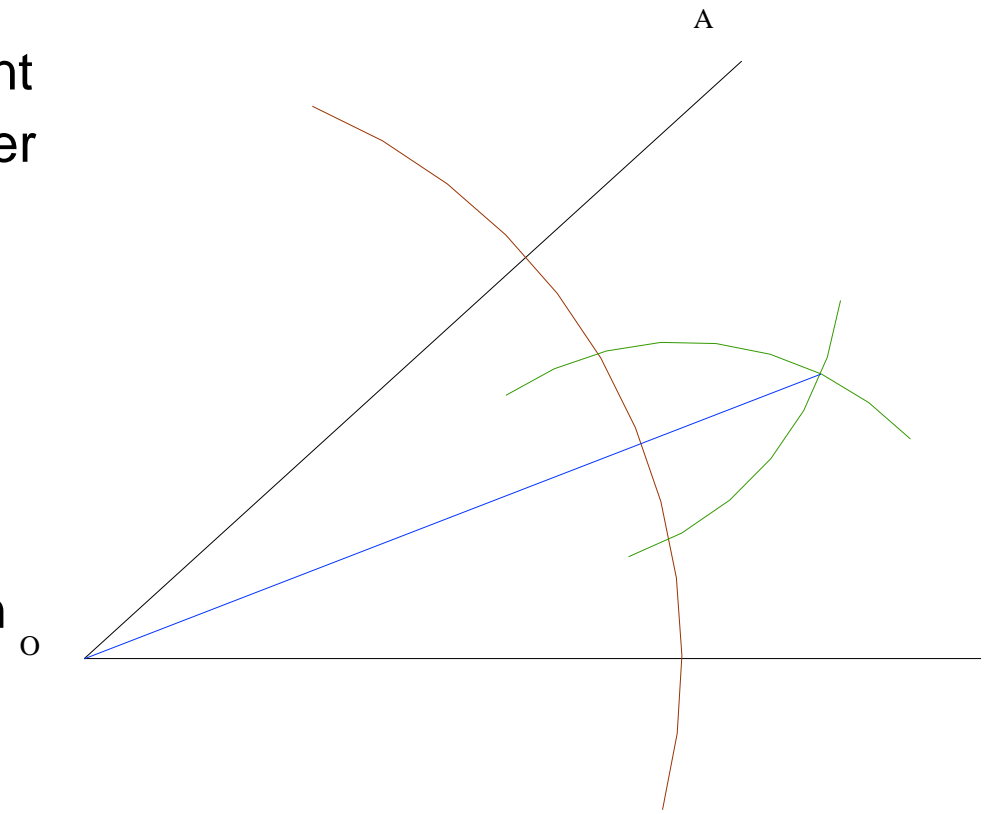

Graphic Construction Example 3

B The line that connects the point O with the last intersection point, as shown in figure is the bisector line of the angle.

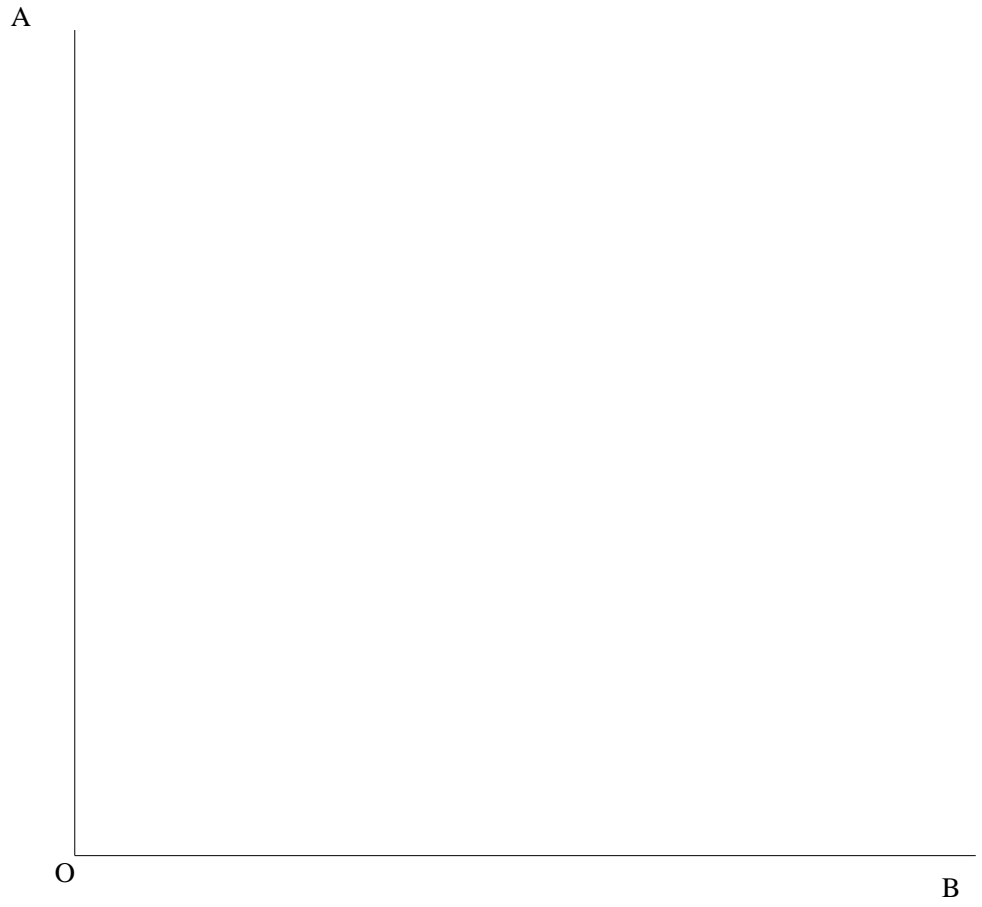

Graphic Construction Example 3

Given the 90° angle, find two lines that pass through the point O and divide the angle in three equal angles (30° each).

Given the 90° angle, find two lines that pass through the point O and divide the angle in three equal angles (30° each).

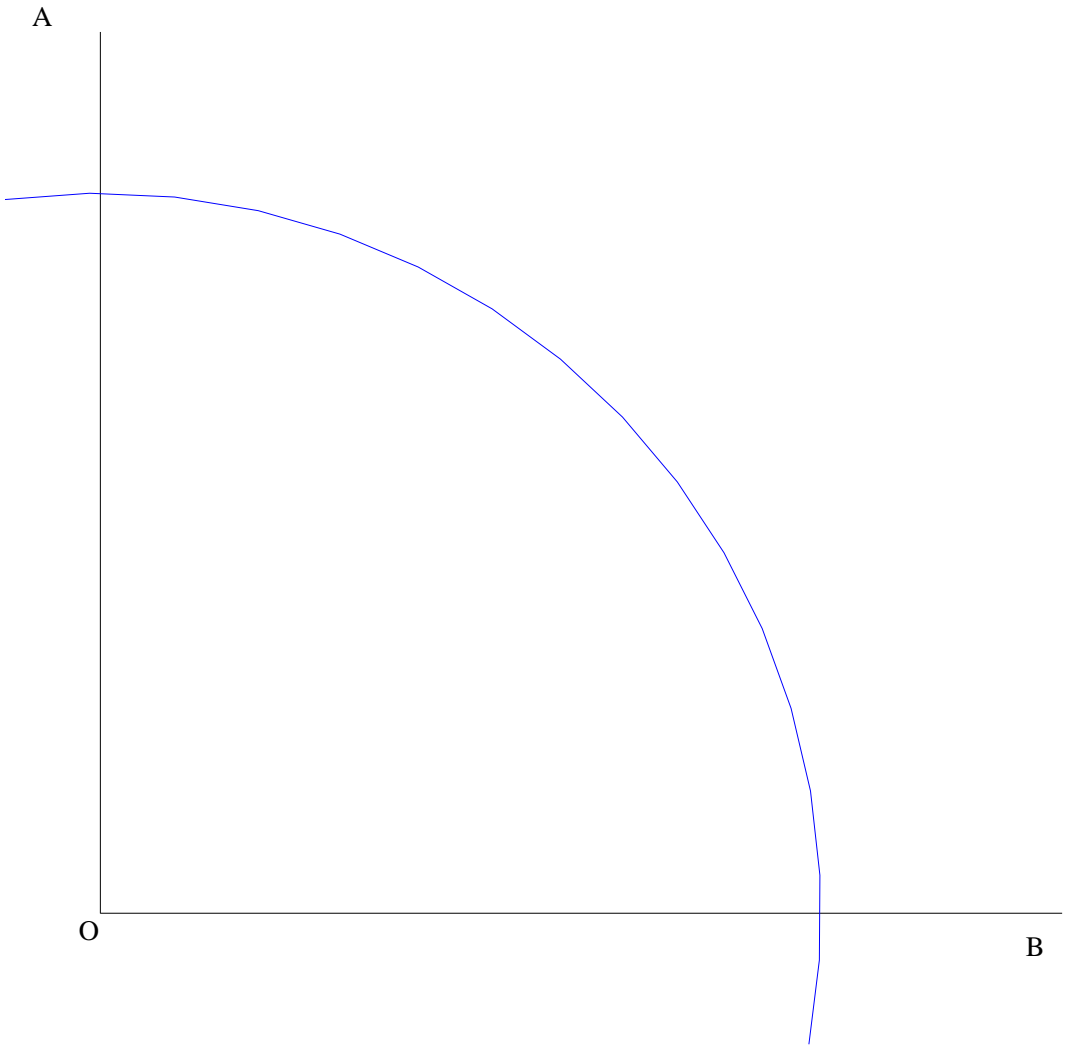

Graphic Construction Example 3

With a convenient opening of the compasses, draw a continuous arc with centre in O that cuts both segments OA and OB through the shortest distance.

Given the 90° angle, find two lines that pass through the point O and divide the angle in three equal angles (30° each).

With a convenient opening of the compasses, draw a continuous arc with centre in O that cuts both segments OA and OB through the shortest distance.

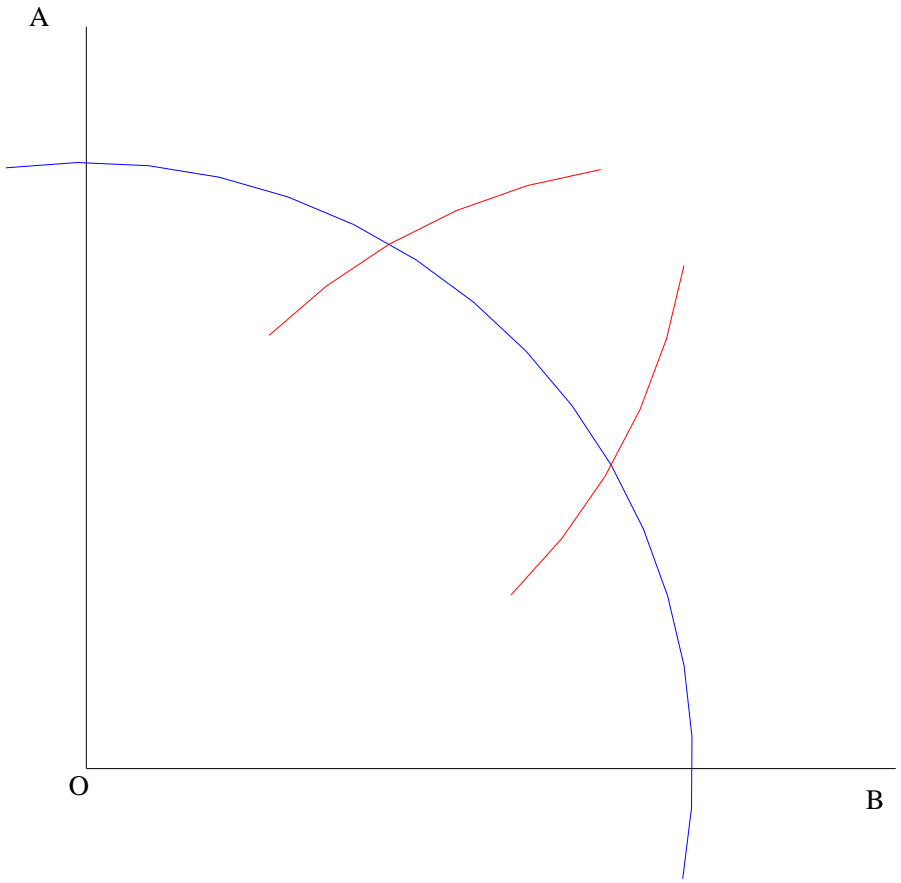

Graphic Construction Example 3

Maintaining the same opening of the compasses, draw arcs to cut the previously drawn arc with the centre at the intersections of the arc with OA and OB respectively.

Given the 90° angle, find two lines that pass through the point O and divide the angle in three equal angles (30° each).

With a convenient opening of the compasses, draw a continuous arc with centre in O that cuts both segments OA and OB through the shortest distance.

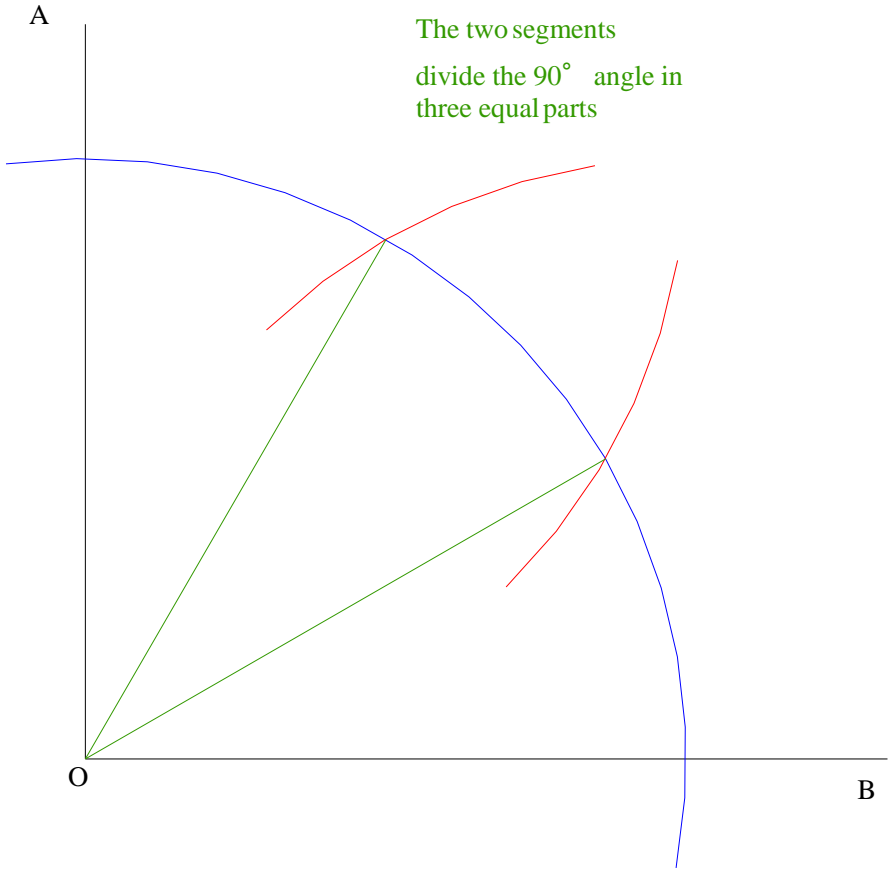

Graphic Construction Example 4

Maintaining the same opening of the compasses, draw arcs to cut the previously drawn arc with the centre at the intersections of the arc with OA and OB respectively.

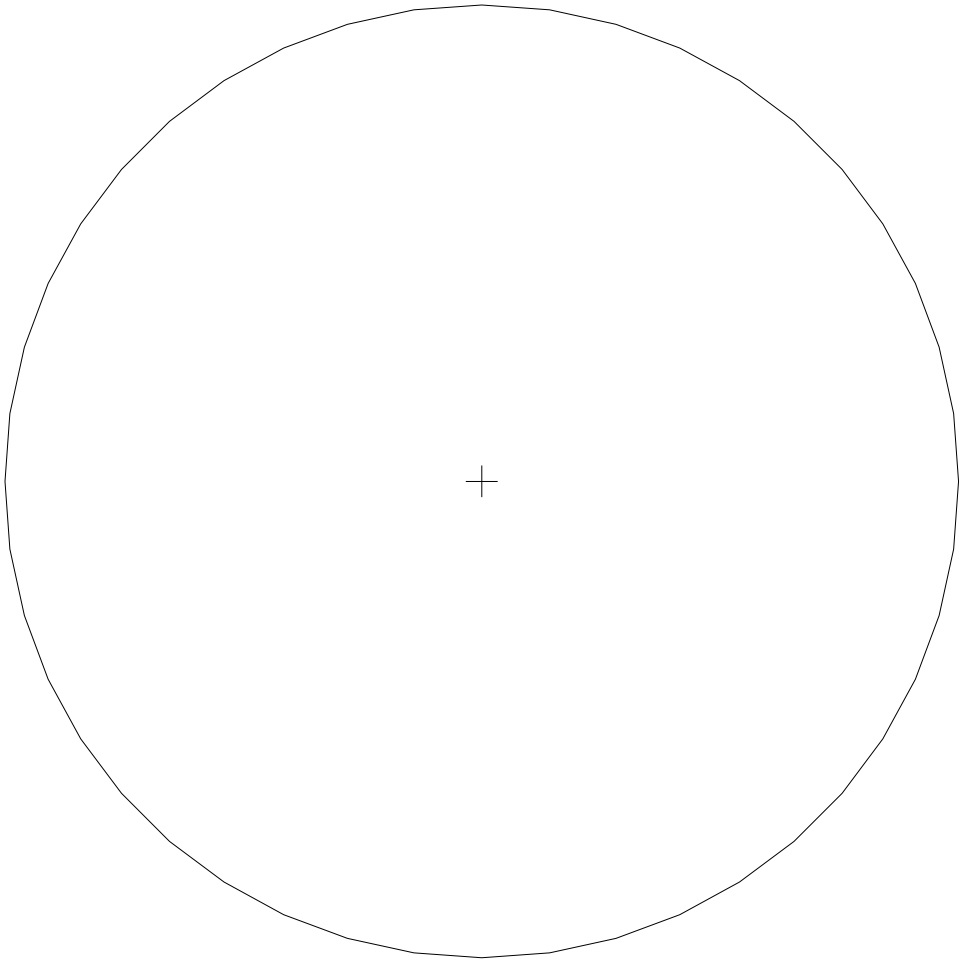

Graphic Construction Example 4

Given a circle of radius R, inscribe a hexagon inside the circle.

Given a circle of radius R, inscribe a hexagon inside the circle.

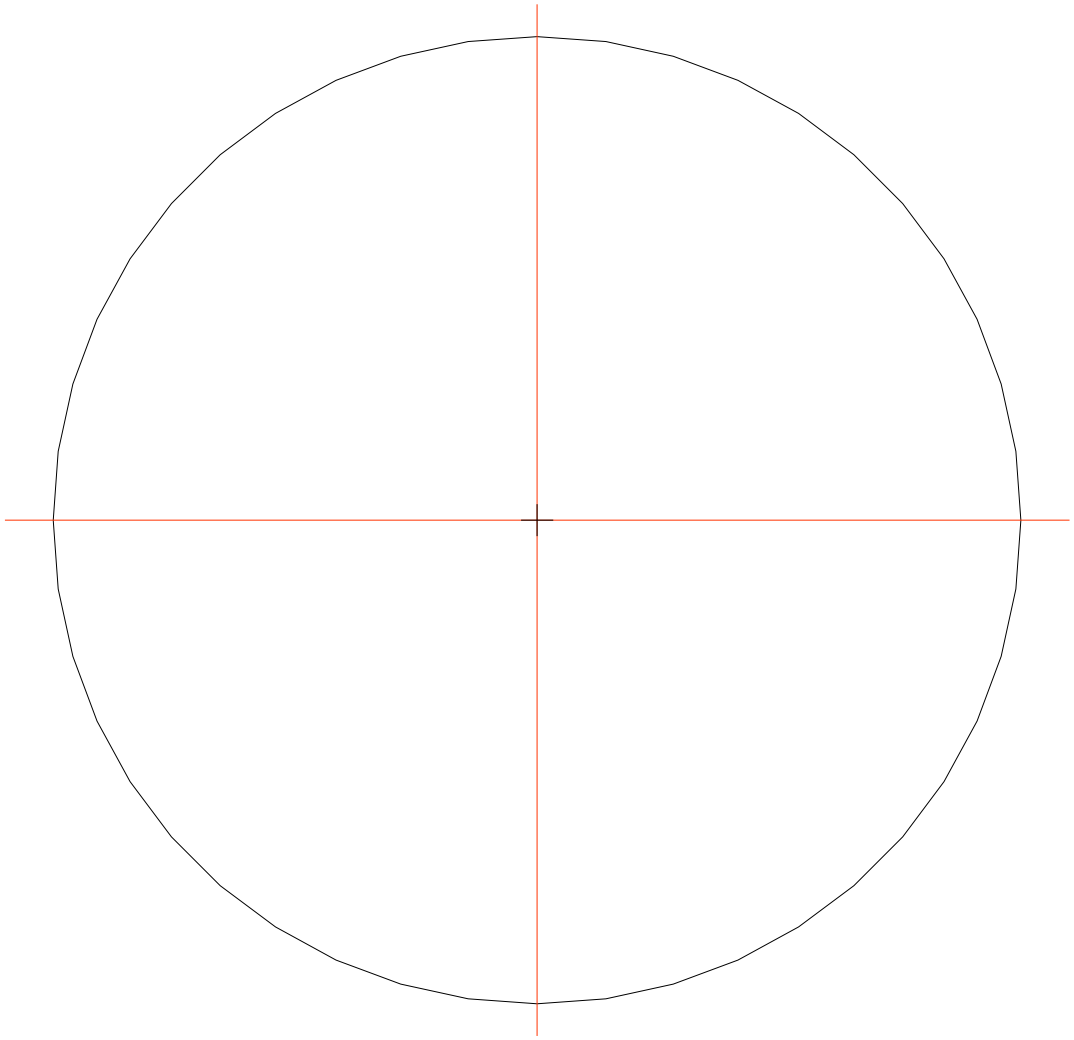

Graphic Construction Example 4

Draw two perpendicular diameters that pass through the centre of the circle. Select one of the diameters as the reference. Two of the sides of the hexagon will be perpendicular to the other diameter.

Given a circle of radius R, inscribe a hexagon inside the circle.

Draw two perpendicular diameters that pass through the centre of the circle. Select one of the diameters as the reference. Two of the sides of the hexagon will be perpendicular to the other diameter.

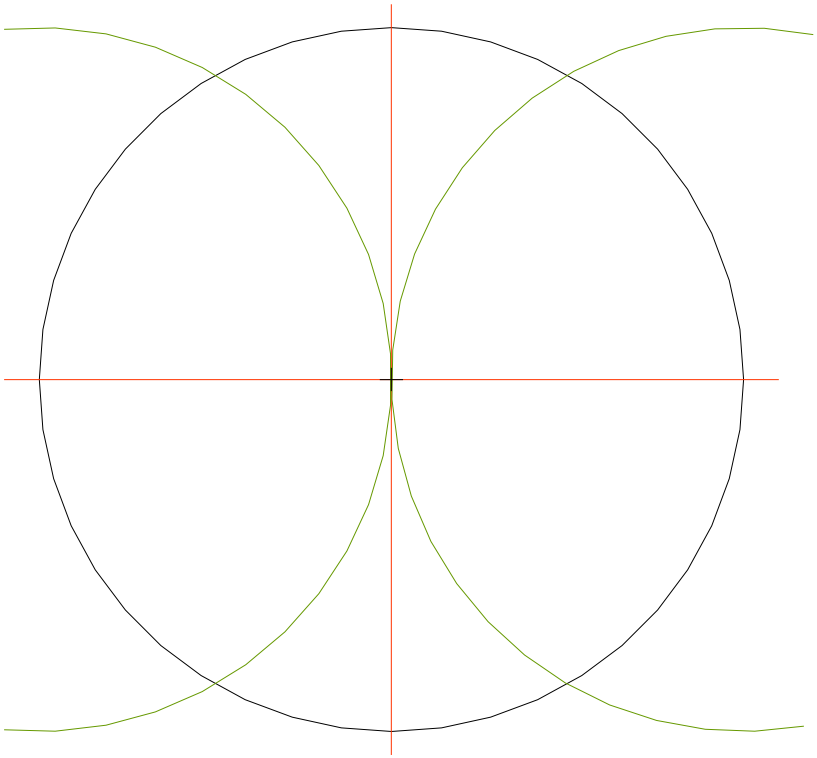

Graphic Construction Example 4

From the intersection of the reference diameter with the circle, draw two arcs of same opening as the circle to intersect the given circle in 4 points.

Given a circle of radius R, inscribe a hexagon inside the circle.

Draw two perpendicular diameters that pass through the centre of the circle. Select one of the diameters as the reference. Two of the sides of the hexagon will be perpendicular to the other diameter.

From the intersection of the reference diameter with the circle, draw two arcs of same opening as the circle to intersect the given circle in 4 points.

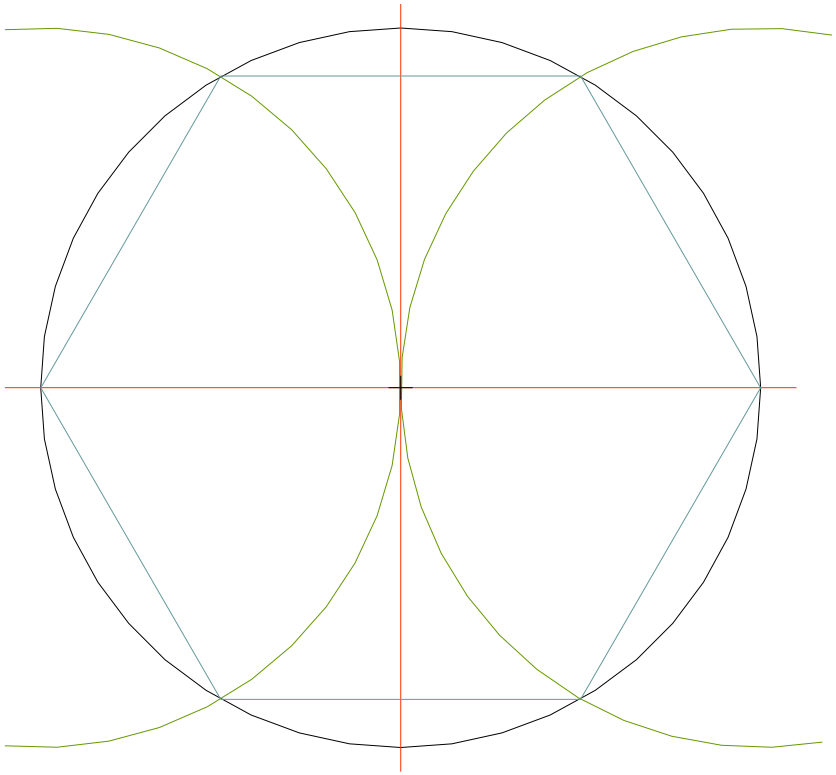

Graphic Construction Example 5

The four points of intersection and the two centre of the arcs will form the hexagon when connected in order.

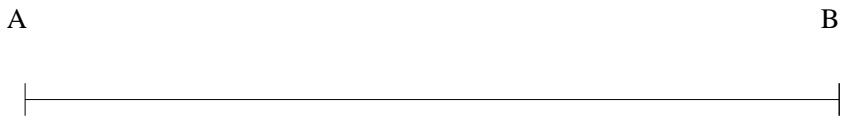

Graphic Construction Example 5

Given the segment AB, find the point D such that the ratio AD/BD is to be 5/6.

Given the segment AB, find the point D such that the ratio AD/BD to be 5/6.

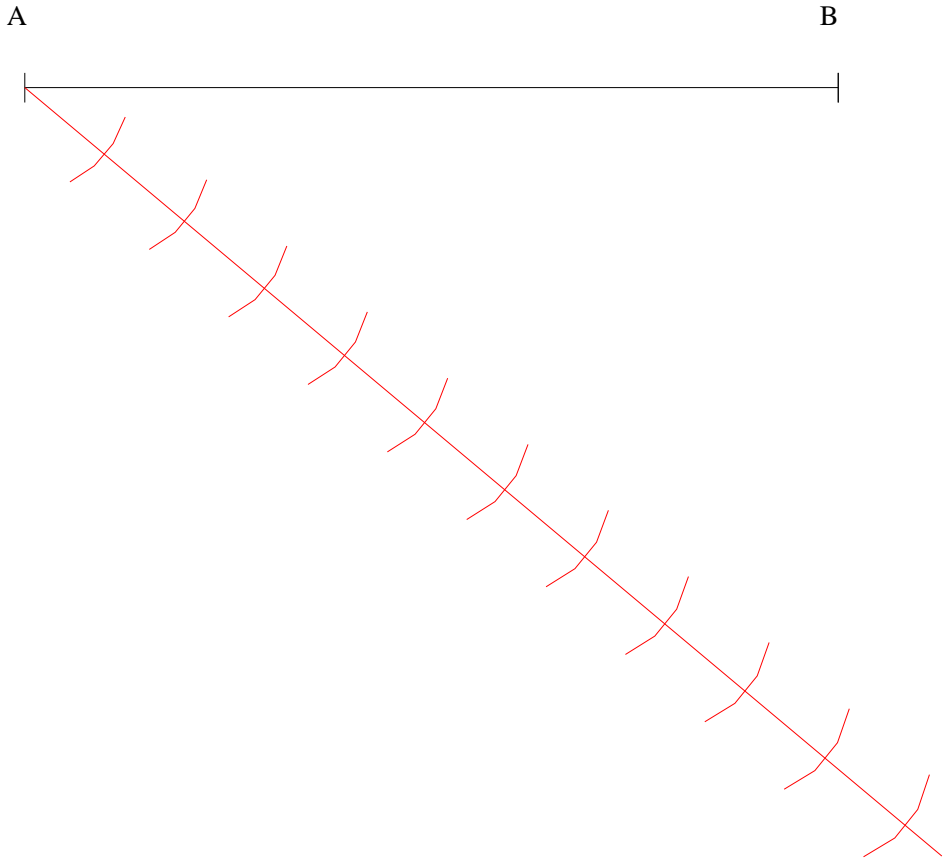

Graphic Construction Example 5

A ratio of 5/8 requires a number of 5 + 6 = 11 equal segments to be built. Draw a line of a convenient direction that passes through either point A or B, as is more convenient. The line should be long enough to accommodate 11 equal segments of an appropriate length.

Given the segment AB, find the point D such that the ratio AD/BD to be 5/6. A ratio of 5/8 requires a number of 5 + 6 = 11 equal segments to be built. Draw a line of a convenient direction that passes through either point A or B, as is more convenient.

The line should be long enough to accommodate 11 equal segments of a appropriate length.

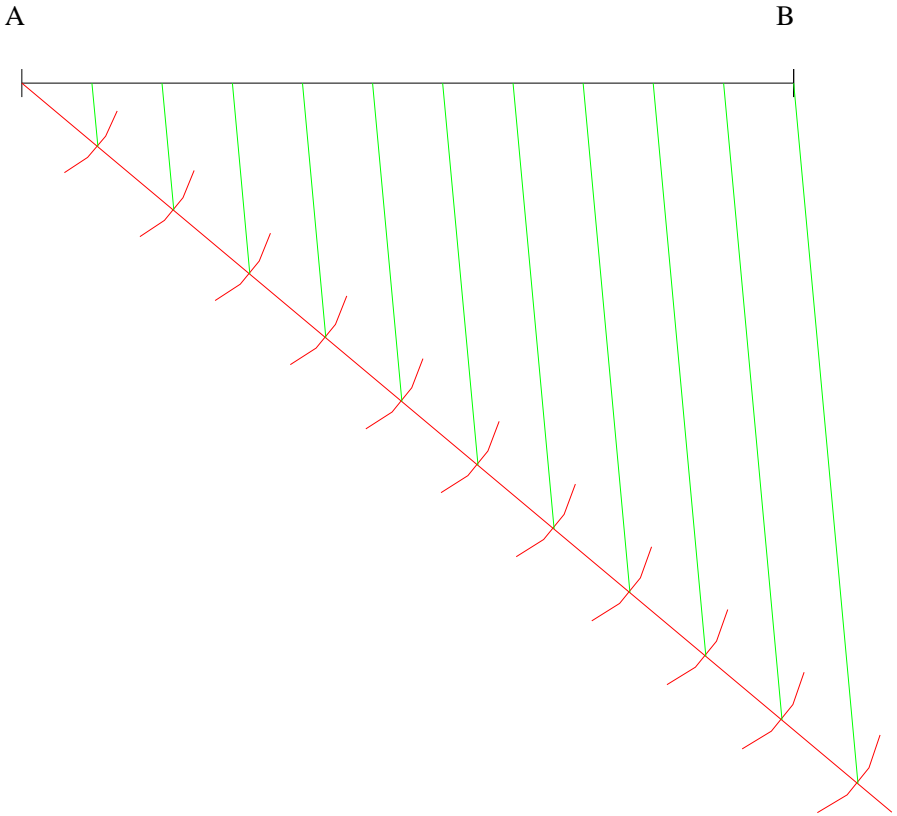

Graphic Construction Example 5

Connect the end of the last drawn segment of the auxiliary line to the other end of the line. Draw parallel lines to the previously described line. The parallel lines will divide the segment AB is 11 equal segments.

Given the segment AB, find the point D such that the ratio AD/BD to be 5/6. A ratio of 5 requires a number of 5 + 6 = 11 equal segments to be built. Draw a line of a convenient direction that passes through either point A or B, as is more convenient. The line should be long enough to accommodate 11 equal segments of an appropriate length.

Connect the end of the last drawn segment of the auxiliary line to the other end of the line. Draw parallel lines to the previously described line. The parallel lines will divide the segment AB is 11 equal segments.

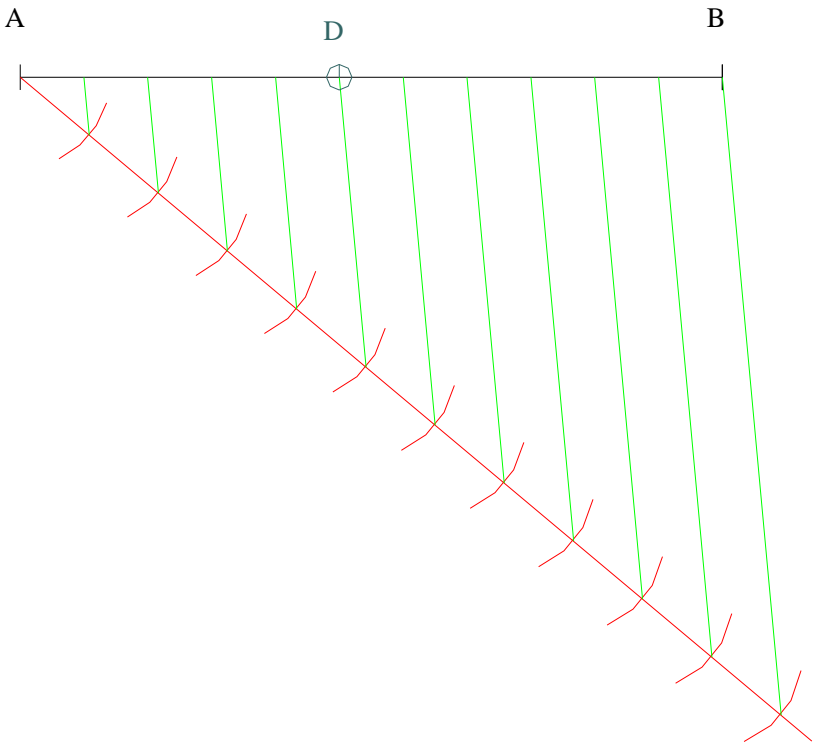

Locate point D on the line AB such that AD = 5 segments while BD = 6 segments.

Laying out an angle

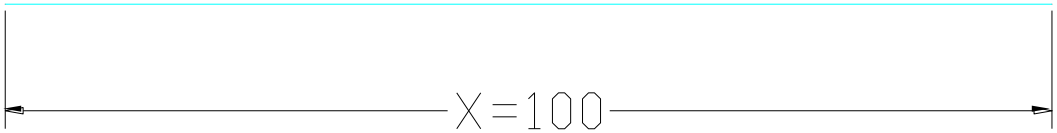

Laying Out An Angle. Sine Method.

Draw line X to any convenient length, preferably 100 units.

Find the sine of angle q in a table of natural sines, multiply by 100.

$$R = X \text{ SIN } \theta$$
$$\theta = 33°16'$$
$$R = 100 \times \text{SIN } 33°16'$$
$$R = 100 \times 0.5485364$$
$$R = 54.85364$$

Laying out an angle

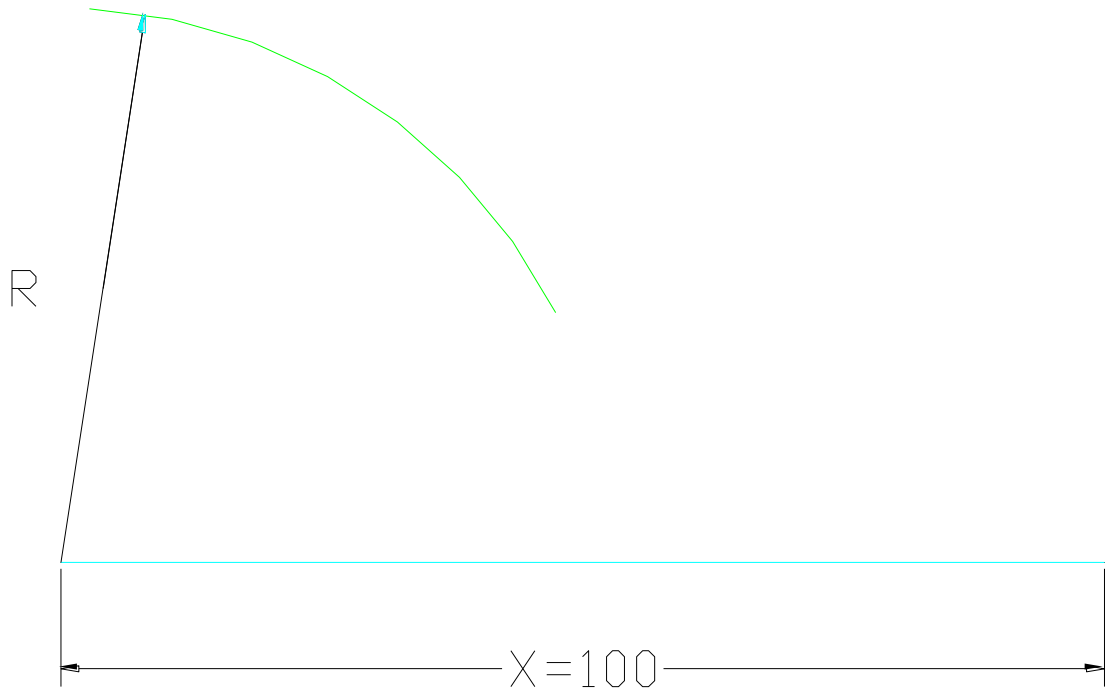

Laying Out An Angle. Sine Method.

Draw line X to any convenient length, preferably 100 units.

Find the sine of angle q in a table of natural sines, multiply by 100, and strike arc R = 54.85364

$$R = X\,\mathrm{SIN}\,\theta$$
$$\theta = 33°16'$$
$$R = 100 \times \mathrm{SIN}\,33°16'$$
$$R = 100 \times 0.5485364$$
$$R = 54.85364$$

Laying out an angle

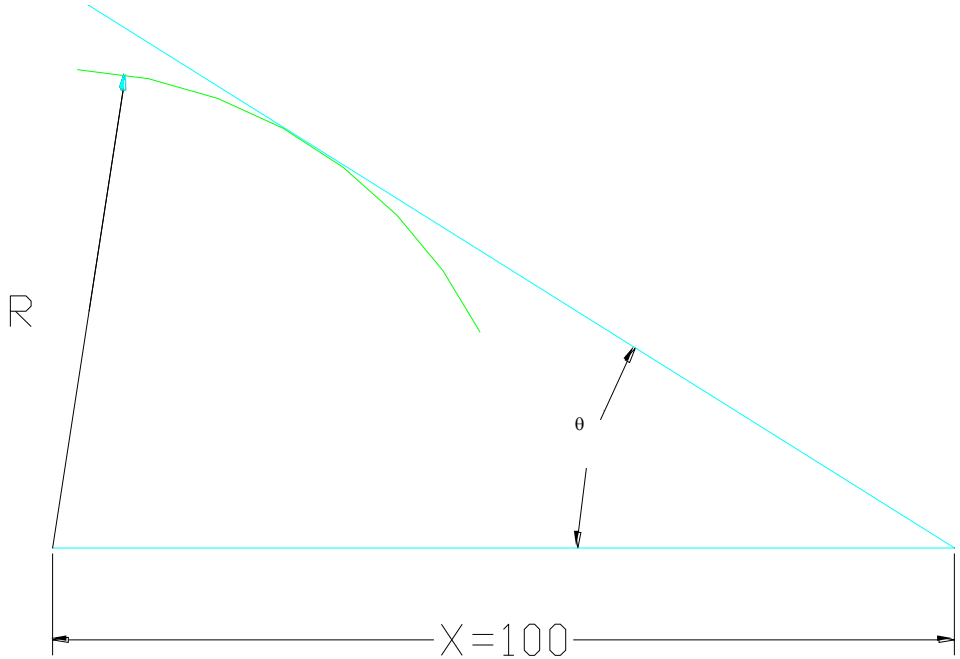

Laying Out An Angle, Sine Method.

Draw line X to any convenient length, preferably 100 units.

Find the sine of angle q in a table of natural sines, multiply by 100, and strike arc R=100SINq.

Draw the other side of the angle tangent to the arc.

$$R = X\mathrm{SIN}\,\theta$$
$$\theta = 33°16'$$
$$R = 100 \times \mathrm{SIN}\,33°16'$$
$$R = 100 \times 0.5485364$$
$$R = 54.85364$$

Transfer a Triangle

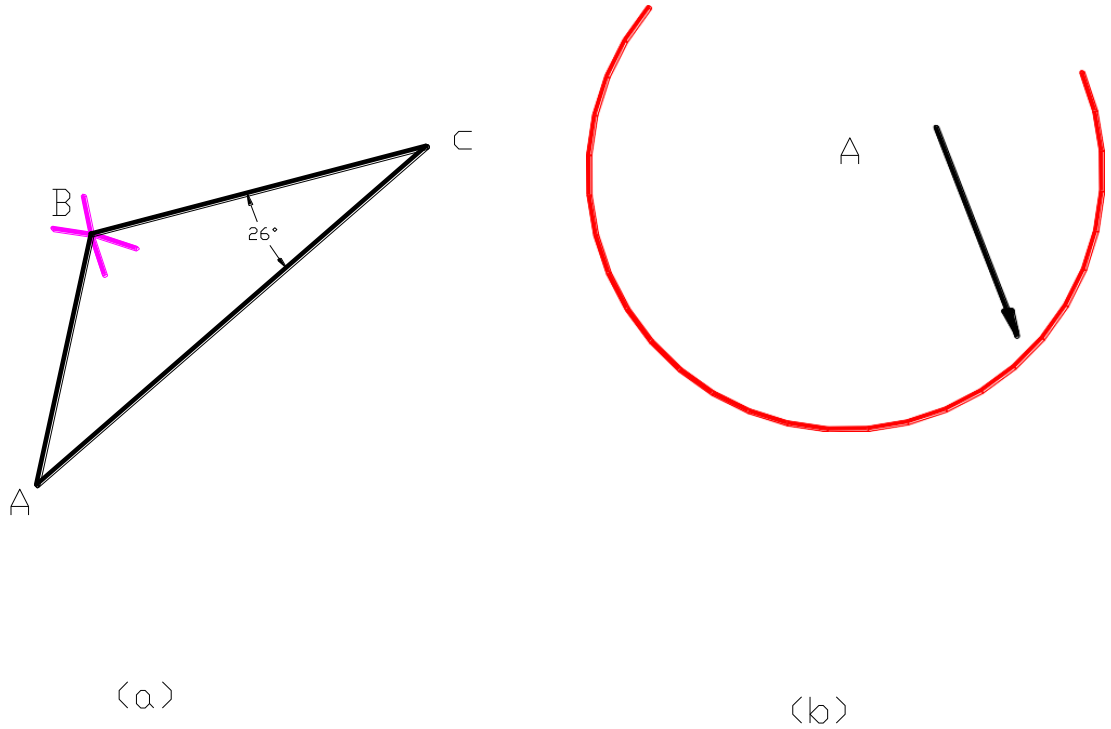

Transferring a Triangle to a New Location.

Set off any side of the given triangle, such as ABC, in the new location. Start from the selected location of the point of choice.

Draw an arc (red) with the center in A of radius AB.

Transfer a Triangle

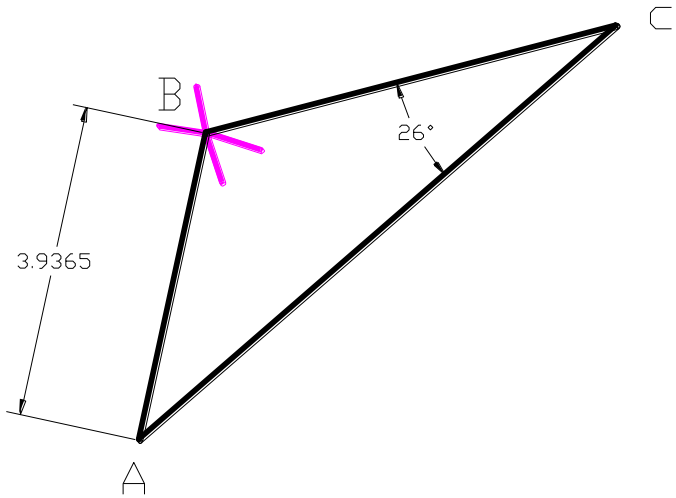

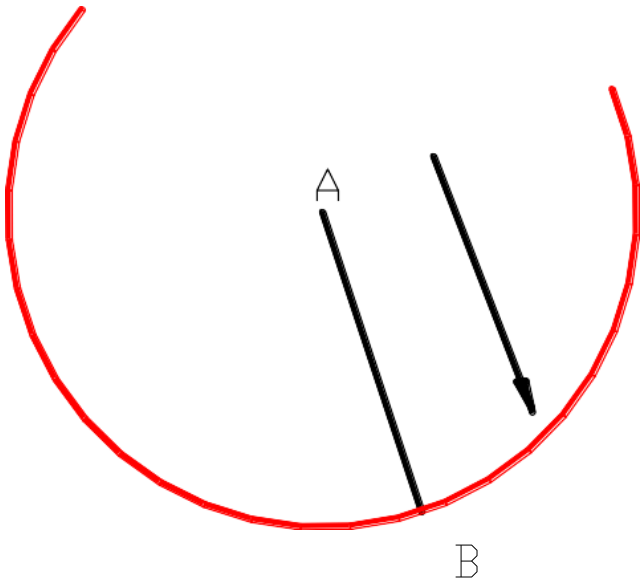

Transferring a Triangle to a New Location.

From A draw a line of the specified direction until intersects the arc.

(a)

Transfer a Triangle

From that point B, draw an arc (blue) with the centre in B of radius BC.

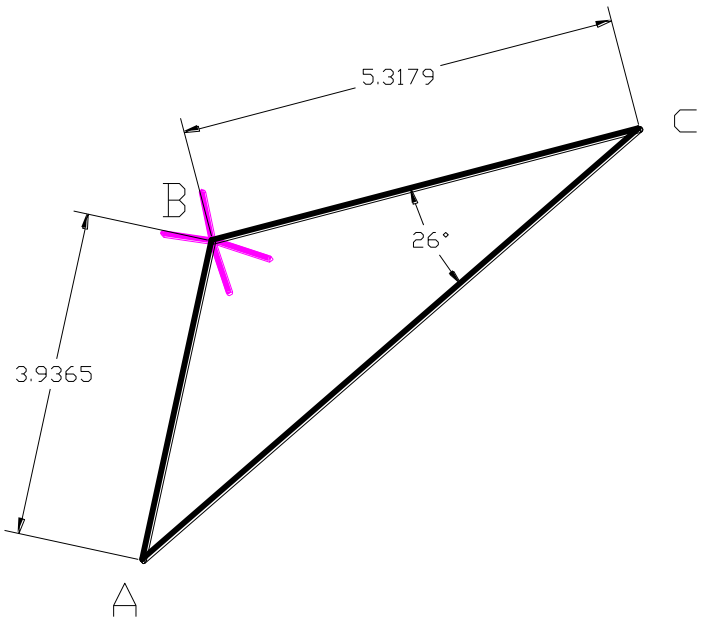

(a)

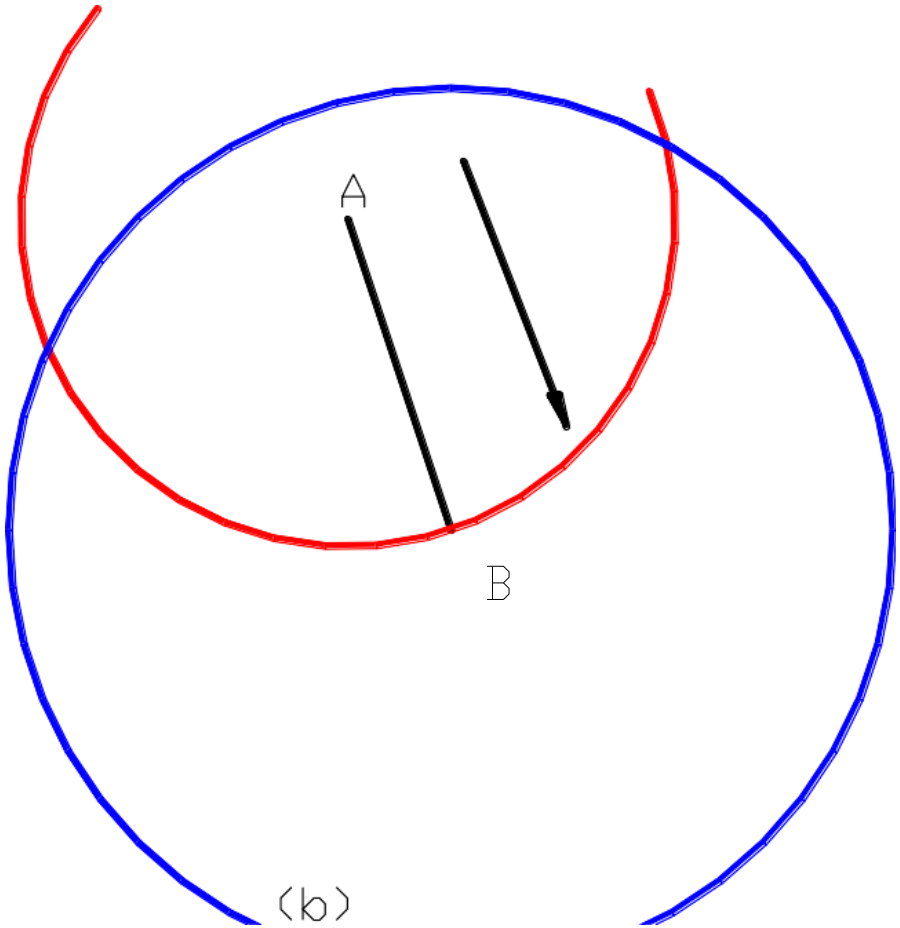

(b)

Transfer a Triangle

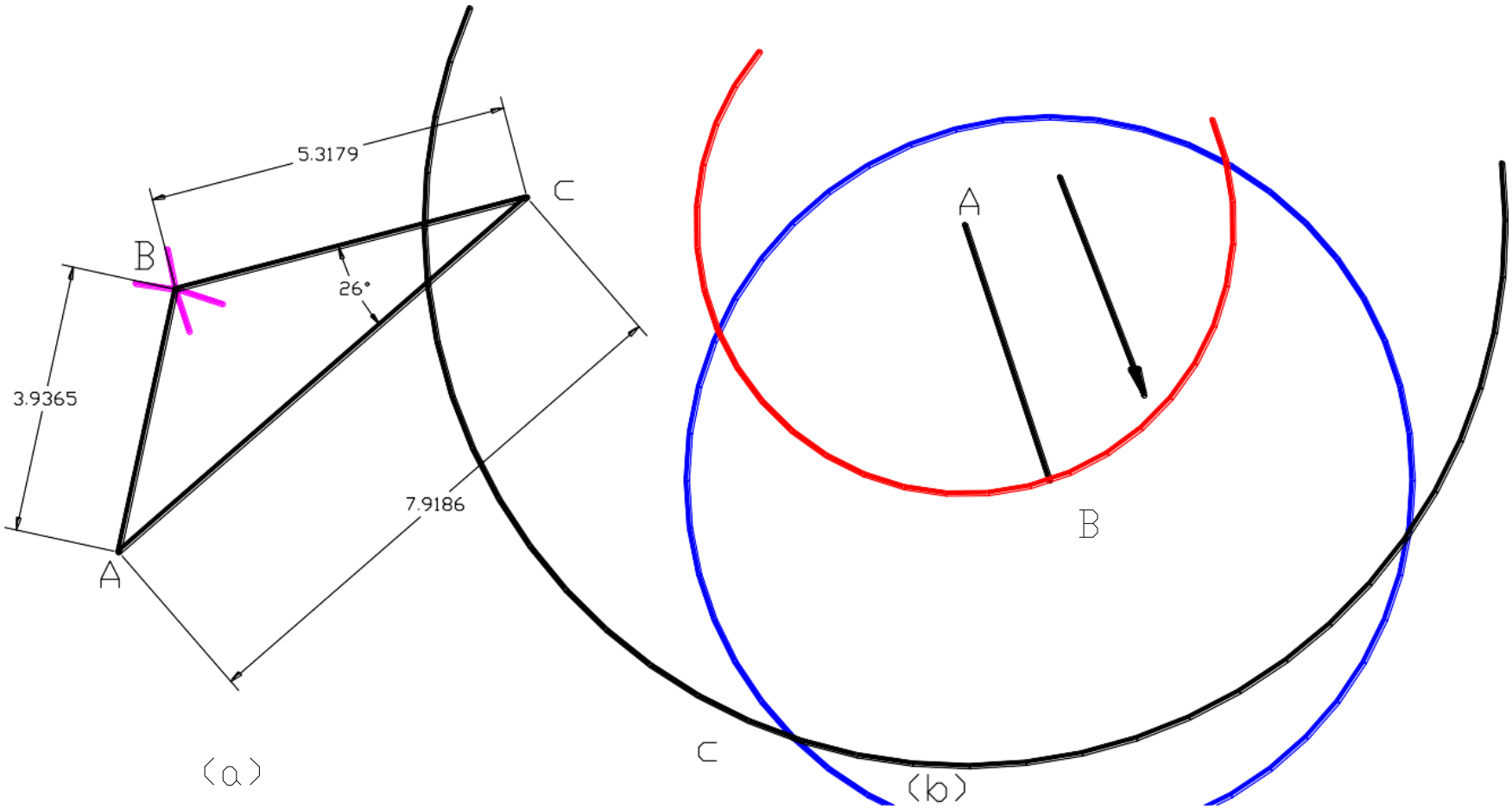

From A point, draw an arc (green) with the center in A and the radius AC.

Transfer a Triangle

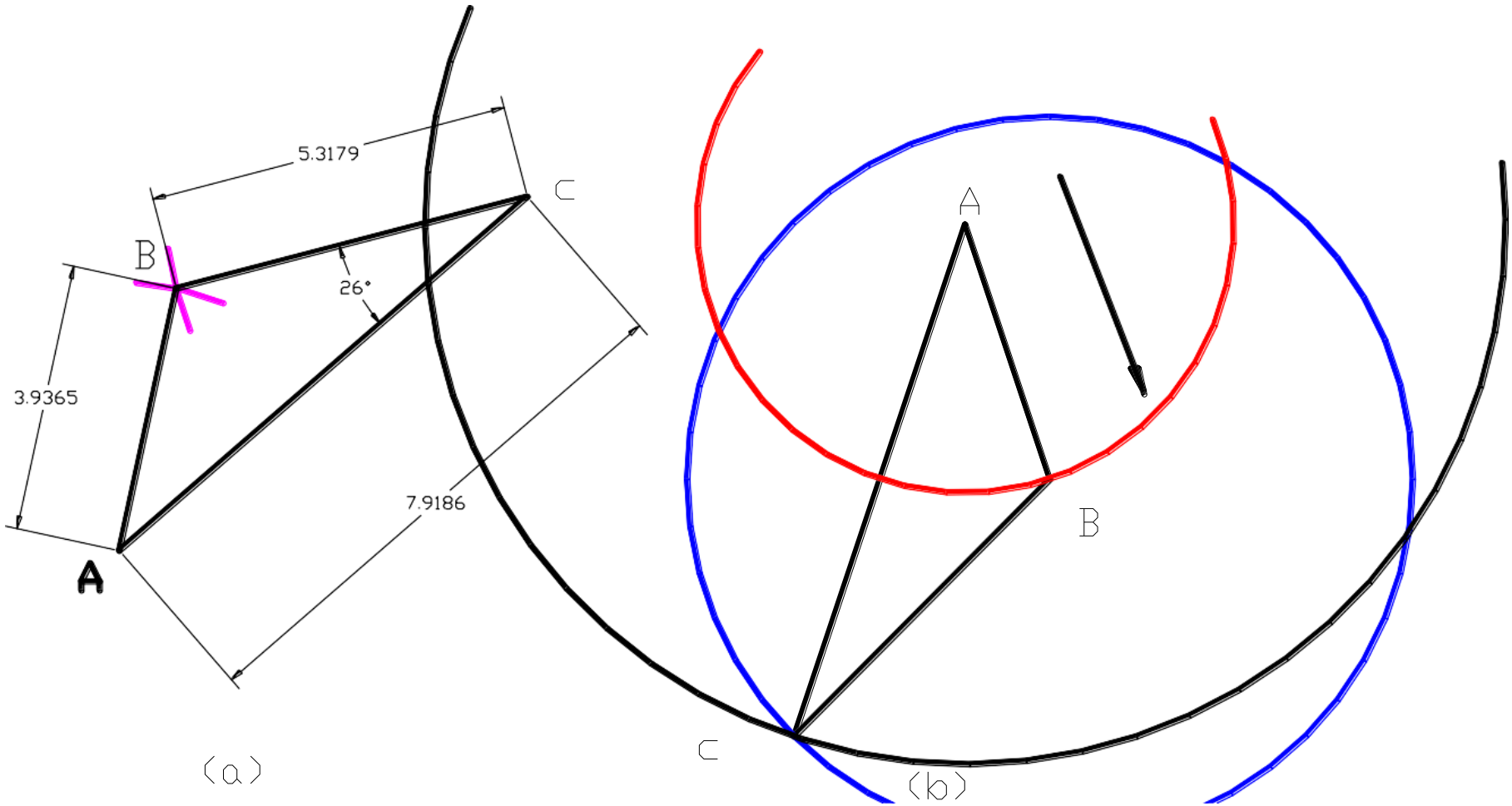

Connect B with C and again C with A. The triangle is relocated.

Draw an Arc Tangent to Two Arcs

To Draw a Circular Arc of a Given Radius R Tangent to Two Given Circular Arcs.

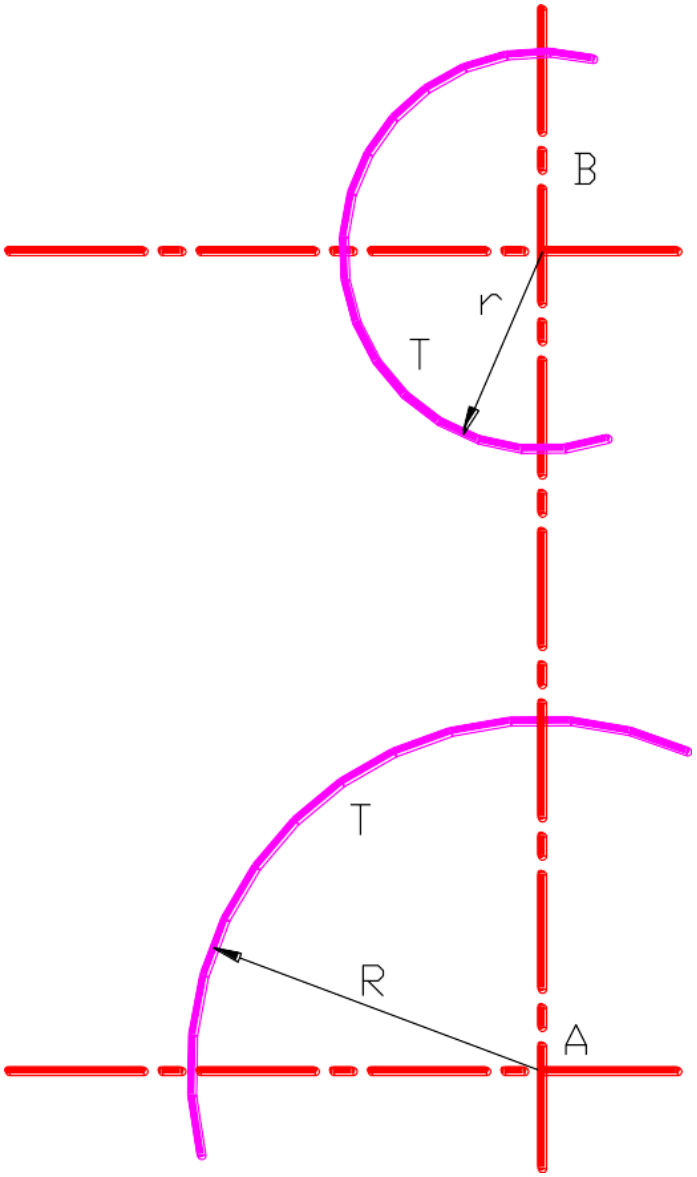

Given the circular arcs with centers A and B, and radius R and r, respectively.

Draw an Arc Tangent to Two Arcs

To Draw a Circular Arc of a Given Radius R Tangent to Two Given Circular Arcs.

Given the circular arcs with centers A and B, and radius R and r, respectively.

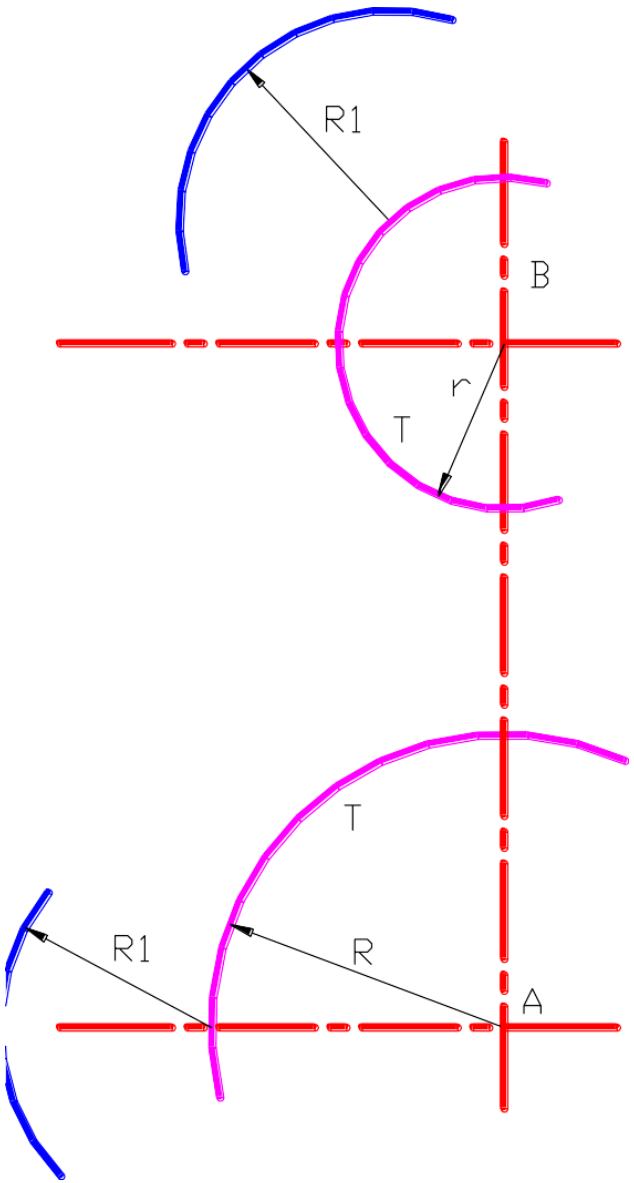

Using A as a center and R1 plus R as a radius, strike an arc parallel to the first arc. Using B as a center and R1 plus r as a radius, strike an intersecting arc parallel to second arc.

Draw an Arc Tangent to Two Arcs

To Draw a Circular Arc of a Given Radius R Tangent to Two Given Circular Arcs.

Given the circular arcs with centers A and B, and radius R and r, respectively.

Using A as a center and R1 plus R as a radius, strike an arc parallel to the first arc. Using B as a center and R1 plus r as a radius, strike an intersecting arc parallel to second arc.

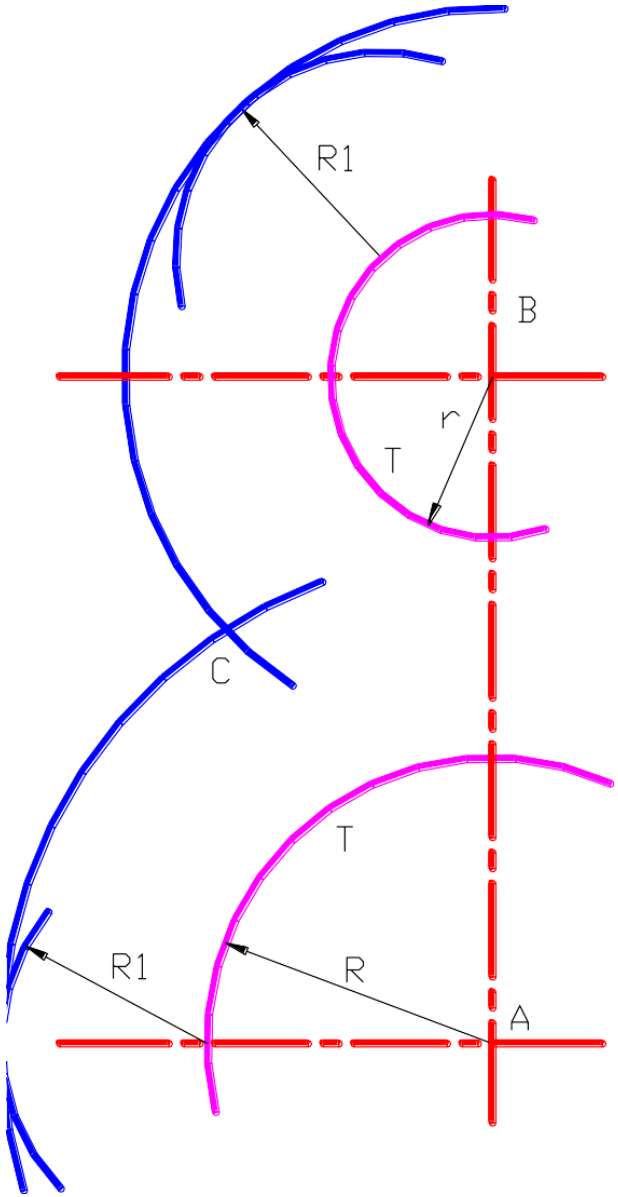

Because each of these intersecting arcs are distance R1, away from arcs, C will be the center for the required arc that is tangent to both.

Draw an Arc Tangent to Two Arcs

To Draw a Circular Arc of a Given Radius R Tangent to Two Given Circular Arcs.

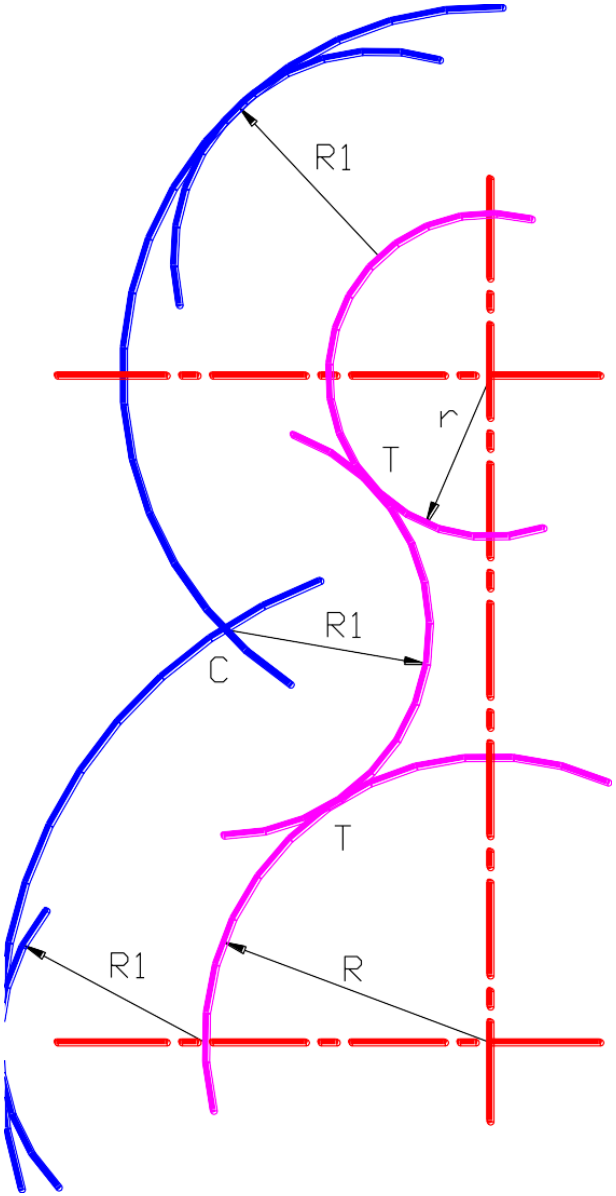

Mark the points of tangency T and T that lie on the lines of centers AC and BC.

Draw an Arc Tangent to Two Lines

Draw a Circular Arc of Radius R Tangent to Two Lines.

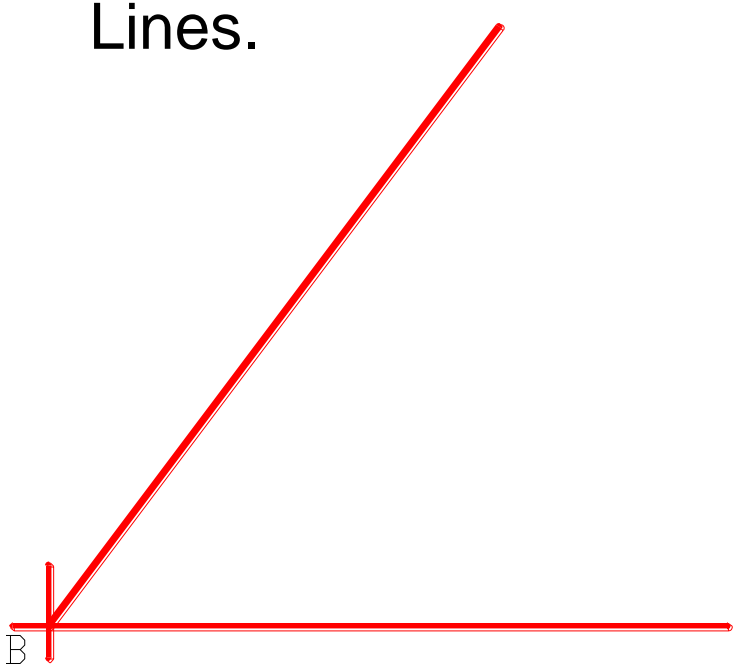

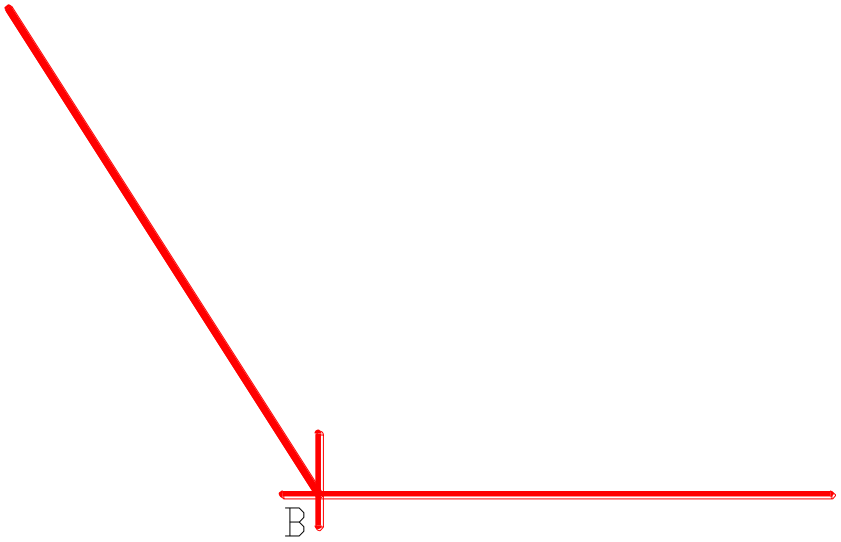

Given the two lines, not at right angles, and the radius R. Draw a Circular Arc of Radius R Tangent to Two Lines.

Draw an Arc Tangent to Two Lines

Draw a Circular Arc of Radius R Tangent to Two Lines.

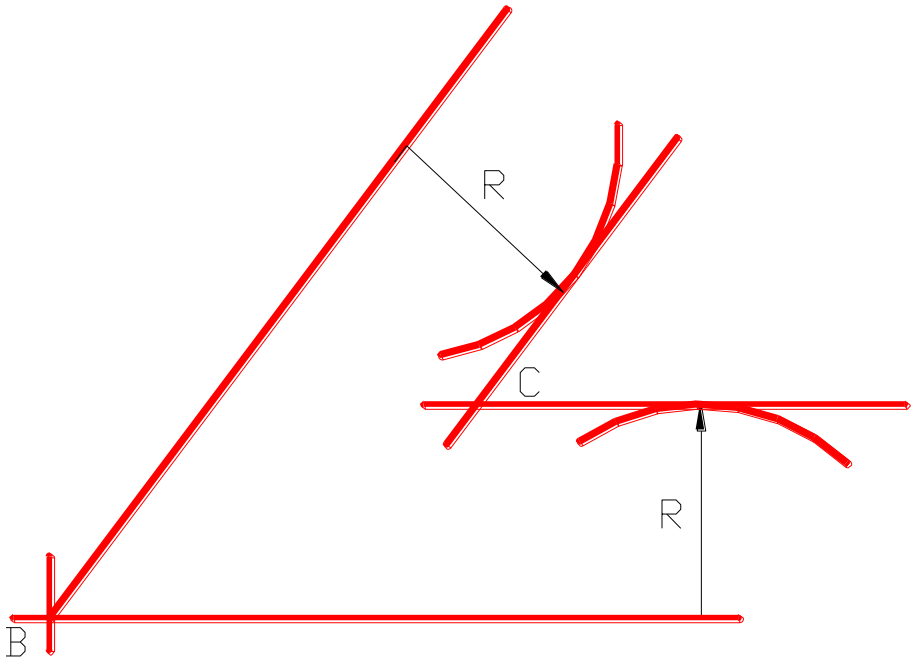

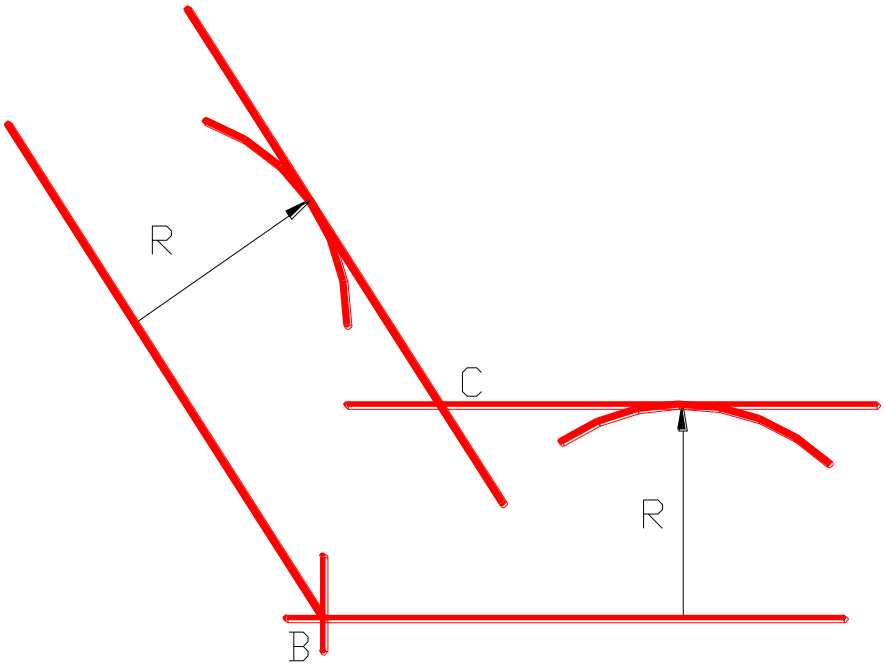

Given the two lines, not at right angles, and the radius R. Draw lines parallel to the given lines at a distance R. Because the point of intersection of these lines is distance R from both given lines, it will be the center C of the required arc.

Draw an Arc Tangent to Two Lines

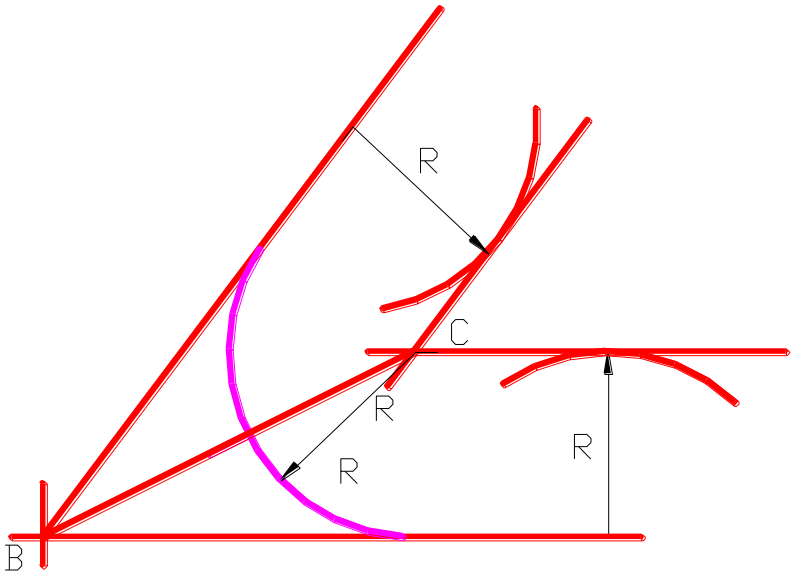

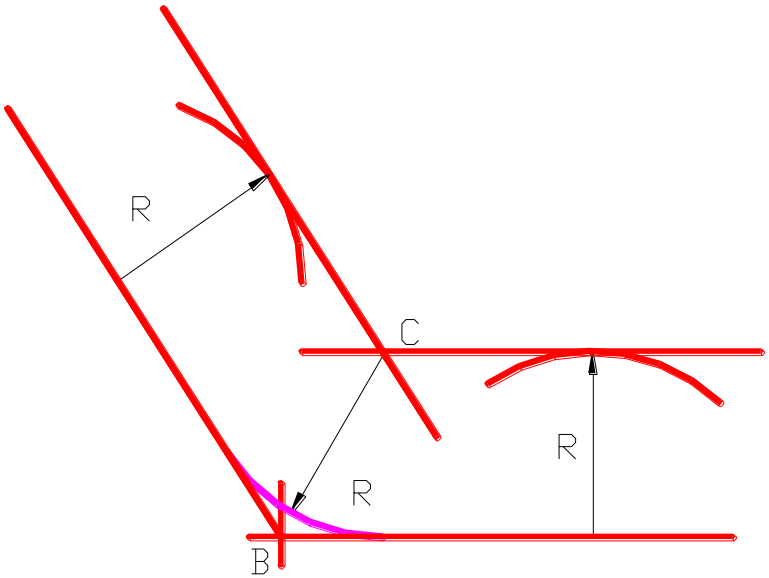

Draw a Circular Arc of Radius R Tangent to Two Lines.

Given the two lines, not at right angles, and the radius R. Draw lines parallel to the given lines at a distance R. Because the point of intersection of these lines is distance R from both given lines, it will be the center C of the required arc.

Draw the arc of radius R.

Draw an Arc Tangent to Two Lines

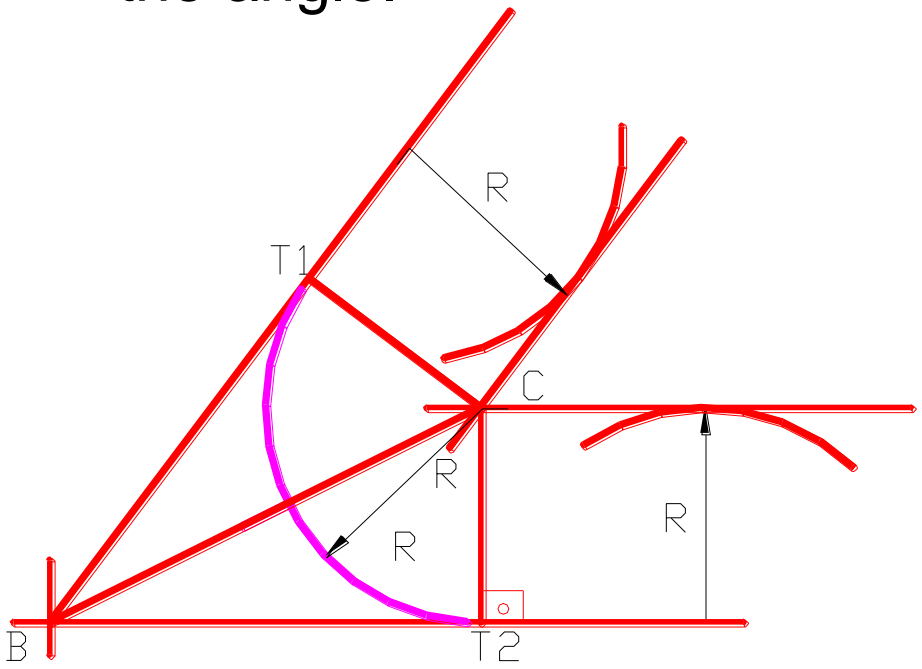

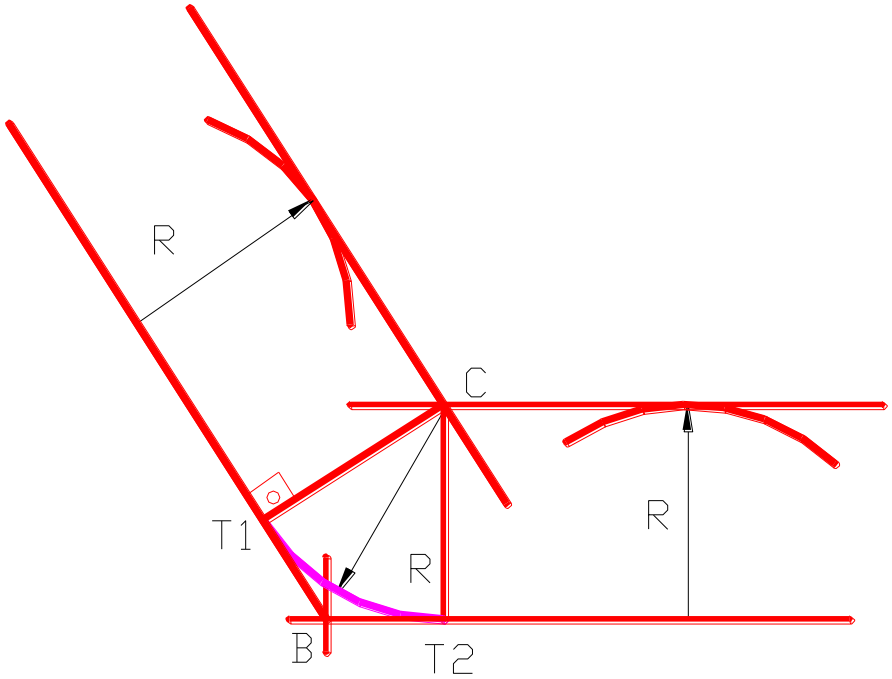

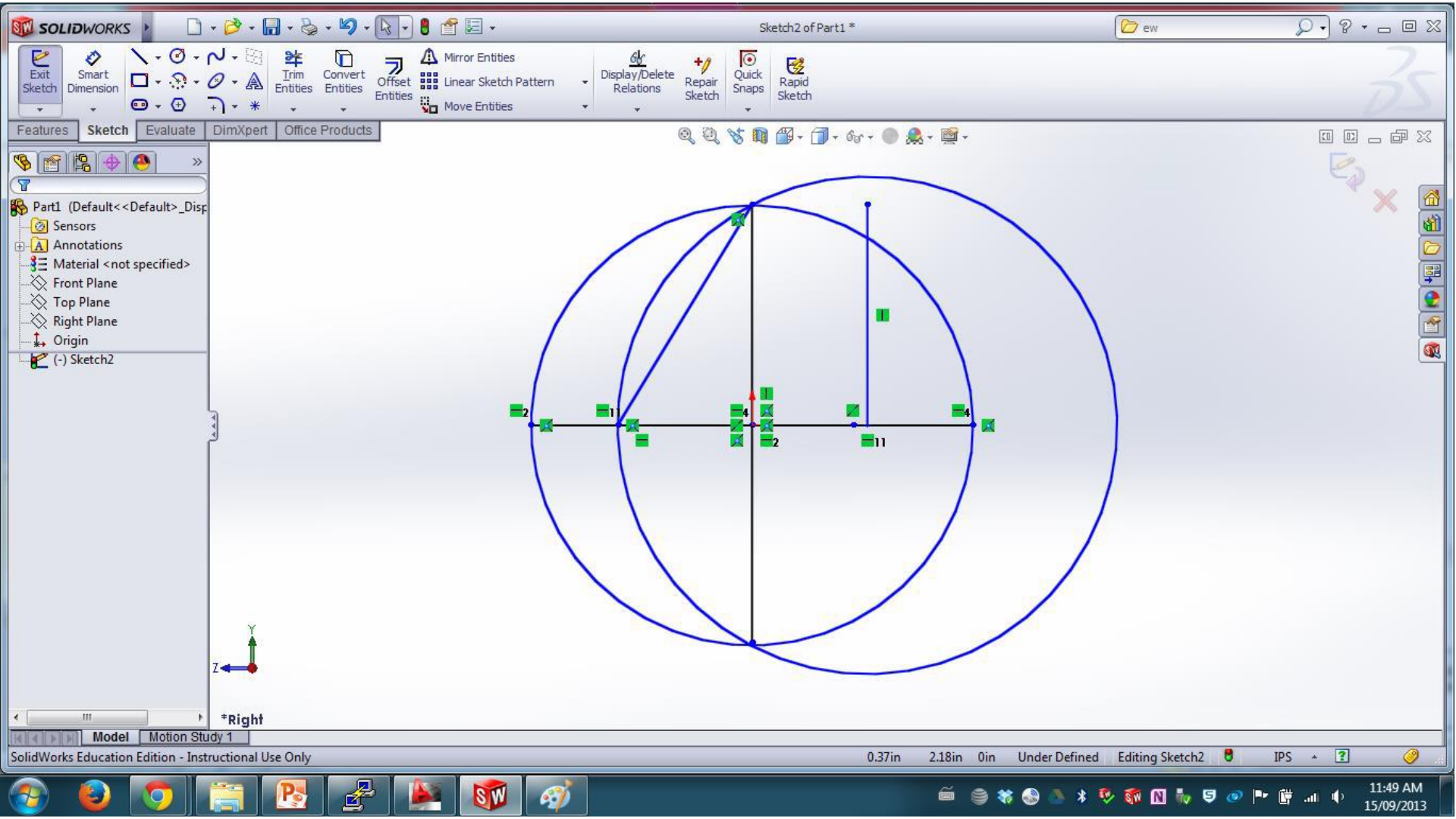

Draw a Circular Arc of Radius R Tangent to Two Lines.

Mark the tangent points T1 and T2 are found at the intersection of the perpendiculars form C to the sides of the angle.

SOLIDWORKS
Sketch2 of Part1 *
Exit Sketch
Smart Dimension
Trim Entities
Convert Entities
Offset Entities
Mirror Entities
Linear Sketch Pattern
Move Entities
Display/Delete Relations
Repair Sketch
Quick Snaps
Rapid Sketch
Features
Sketch
Evaluate
DimXpert
Office Products
Part1 (Default<<Default>_Disp
Sensors
Annotations
Material <not specified>
Front Plane
Top Plane
Right Plane
Origin
(-) Sketch2
*Right
Model
Motion Study 1
SolidWorks Education Edition - Instructional Use Only
0.37in
2.18in
0in
Under Defined
Editing Sketch2
IPS
11:49 AM
15/09/2013

Computer Assisted Design

ADVANTAGES

- Create a traceable record in the documentation
- Integration of analysis, manufacturing, cost analysis
- Solid modeling - assembly and interference analysis
- Easy portable and shareable documentation

DISADVANTAGES

- More effort in design
- No more drafting personnel (?)

Computer Assisted Design

Types of CAD tools

- Comprehensive – with integrated modules for stress analysis, thermal analysis – etc. (Ex: CATIA, Pro ENGINEER, IDEAS)
- Drafting – low end CAD tools (AutoCAD)

Cost is proportional to the capability of the tool

- 85% of companies use low end CAD tools

INTRODUCTION TO AUTOCAD

COMPUTER ASSISTED DESIGN

CAD Software

Used to facilitate design

- Better quality drawings (accuracy 10-14 of a unit)
- Easier to operate modifications
- Convenient archiving
- Structured organization of the documentation
- Portability and exchange
- Synergy
- Integrated approach on design, analysis, optimization, etc.

CAD Software

Disadvantages:

- Requires special training.
- Difficult to be used in the preliminary ideation process (free hand sketching).
- Requires expensive software and computing equipment.
- If not used to the entire capability, such CAD tools are more liability than advantage.

AutoCAD

Basic introduction to AutoCAD

- Used by many small industries
  - cost-based decision
  - Practicability-based decision
- Requires other pieces of software to be able to integrate the design with the analysis

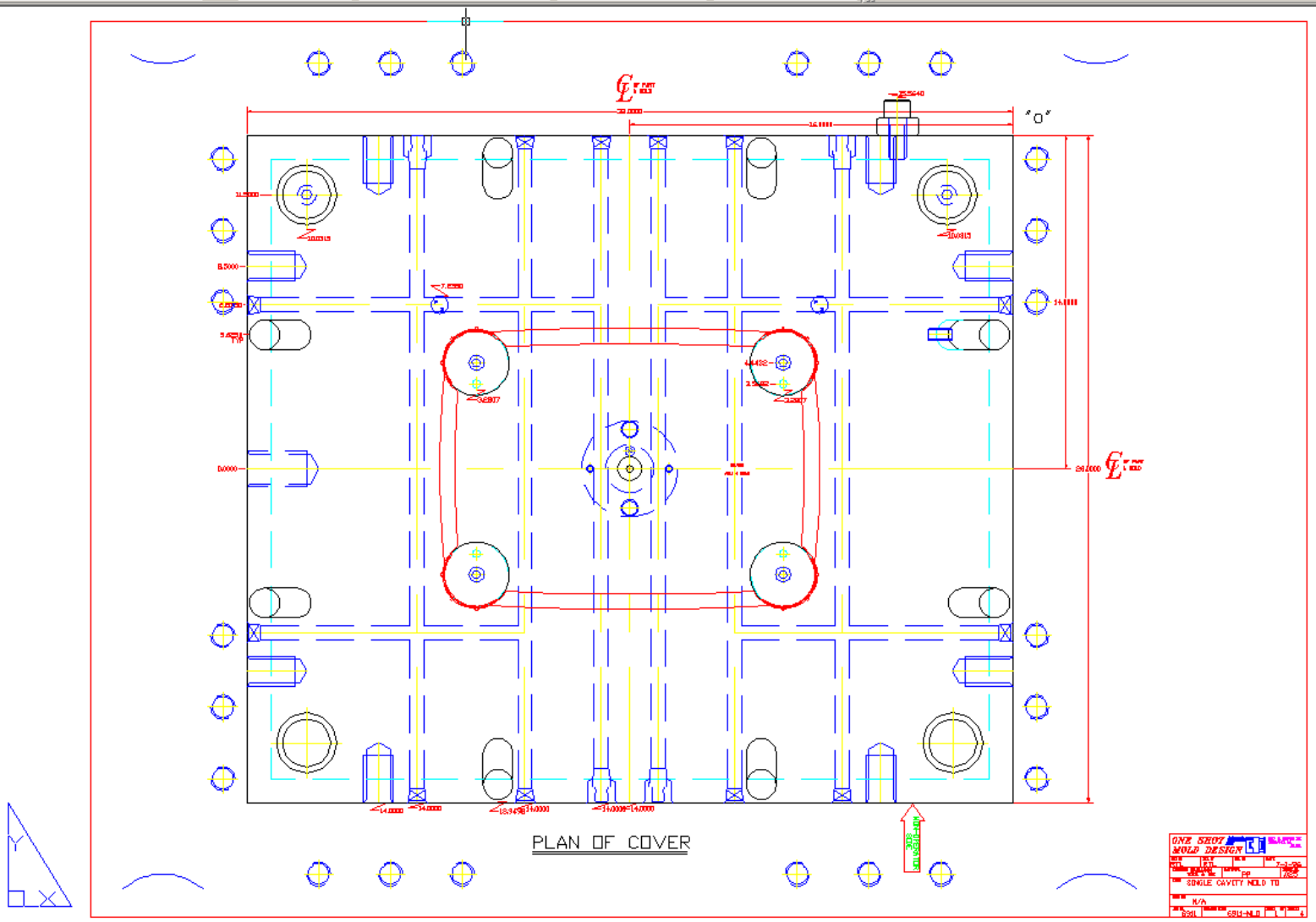

AutoCAD 2002 - [C:\Program Files\AutoCAD 2002\Sample\Single cavity mold.dwg]

File Edit View Insert Format Tools Draw Dimension Modify Image Window Help

Model | Plan of Cover | Plan of Ejector | Section A-A | Section B-B

```
ZOOM
Specify corner of window, enter a scale factor (nX or nXP), or
[All/Center/Dynamic/Extents/Previous/Scale/Window] <real time>: w
Specify first corner: Specify opposite corner:
Command:
```

9.5807, 0.6688, 0.0000 SNAP GRID ORTHO POLAR OSNAP OTRACK LWT PAPER

Start | ANSYS 7.1 O... | ANSYS Unive... | b2 | websiteDR | New_stuff | Microsoft Po... | AutoCAD 20... | 3:21 PM

AutoCAD 2002 - [Drawing1.dwg]

File Edit View Insert Format Tools Draw Dimension Modify Image Window Help

New... Ctrl+N
Open... Ctrl+O
Close
Partial Load

Save Ctrl+S
Save As...
eTransmit...
Publish to Web...
Export...

Page Setup...
Plotter Manager...
Plot Style Manager...
Plot Preview
Plot... Ctrl+P

Drawing Utilities
Send...
Drawing Properties...

1 Drawing15.dwg
2 F:\Drive_F\...\Prob.28.dwg.dwg
3 F:\Drive_F\...\Prob.31.dwg.dwg
4 F:\Drive_F\...\Prob.09.dwg.dwg

Exit

ByLayer ByLayer ByLayer ByColor Standard

Y
X

Model Layout1 Layout2

```
C:\Program Files\Ansys Inc\CAD Integration\Mechanical Desktop\MD4PlugInU.arx
cannot find a dll or other file that it needs.
AutoCAD menu utilities loaded.
Command:
Command:
```

Opens an existing drawing file: OPEN

Start ANSYS 7.1 O... ANSYS Unive... b2 websiteDR New_stuff Microsoft Po... AutoCAD 20... 3:17 PM

AutoCAD 2002 - [Drawing1.dwg]

File Edit View Insert Format Tools Draw Dimension Modify Image Window Help

0 | ByLayer | ByLayer | ByLayer | ByColor | Standard

Options

Current profile: <<Unnamed Profile>> Current drawing: Drawing1.dwg

Files | Display | Open and Save | Plotting | System | User Preferences | Drafting | Selection | Profiles

Window Elements

- [x] Display scroll bars in drawing window
- [ ] Display screen menu

5 Text lines in command line window

Colors... Fonts...

Display resolution

100 Arc and circle smoothness

8 Segments in a polyline curve

0.5 Rendered object smoothness

4 Contour lines per surface

Layout elements

- [x] Display Layout and Model tabs
- [x] Display margins
- [x] Display paper background
  - [x] Display paper shadow
- [x] Show Page Setup dialog for new layouts
- [x] Create viewport in new layouts

Display performance

- [ ] Pan and zoom with raster image
- [x] Highlight raster image frame only
- [ ] True color raster images and rendering
- [x] Apply solid fill
- [ ] Show text boundary frame only
- [ ] Show silhouettes in wireframe

Crosshair size

5

Reference Edit fading intensity

50

OK Cancel Apply Help

Y X

Model Layout1 Layout2

```
AutoCAD menu utilities loaded.
Command:
Command:
Command:
```

13.1655, 8.9928, 0.0000 SNAP GRID ORTHO POLAR OSNAP OTRACK LWT MODEL

Start | ANSYS 7.1 O... | ANSYS Unive... | b2 | websiteDR | New_stuff | Microsoft Po... | AutoCAD 20... | 3:19 PM

AutoCAD 2002 - [Drawing1.dwg]

File Edit View Insert Format Tools Draw Dimension Modify Image Window Help

0 | ByLayer | ByLayer | ByLayer | ByColor | Standard

Y

X

Model | Layout1 | Layout2

```
Command:
Command: _rectang
Specify first corner point or [Chamfer/Elevation/Fillet/Thickness/Width]:
Specify other corner point or [Dimensions]:
Command:
```

8.8943, 3.0327, 0.0000 | SNAP | GRID | ORTHO | POLAR | OSNAP | OTRACK | LWT | MODEL

Start | ANSYS 7.1 O... | ANSYS Unive... | b2 | websiteDR | New_stuff | Microsoft Po... | AutoCAD 20... | 3:22 PM

Begin AutoCAD

AUTOCAD DEMO

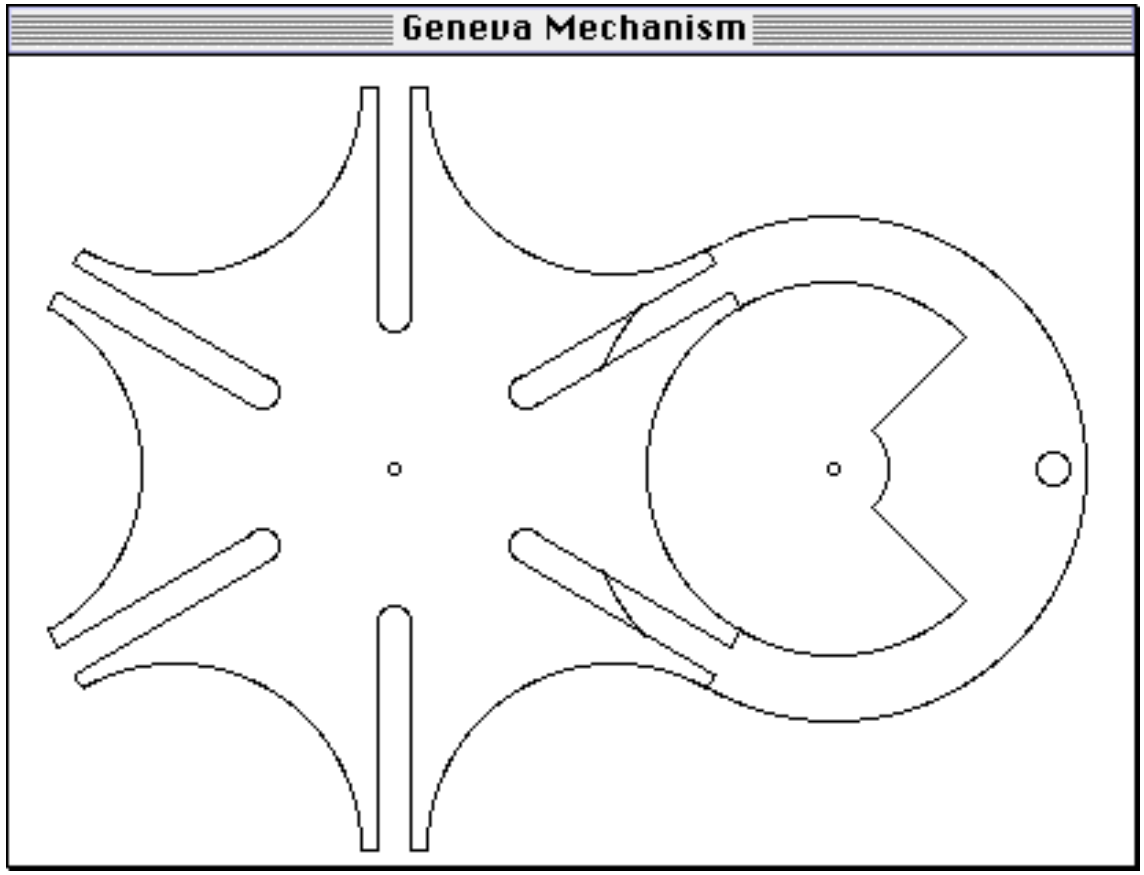

http://www.ugs.com/products/open/d-cubed/animations/aem/product_animation_geneva.htm