MAT 1332, Spring/Summer 2012 Assignment 3

Due June 12, 2012 at the beginning of class.

Late assignments will **not** be accepted; **nor** will unstapled assignments.

Instructor: Olga Vasilyeva

Student Name _____ Student Number _____

QUESTION 1. Consider the differential equation

$$\frac{dy}{dt} = y^2 + 9.$$

(a) Is this a pure time or an autonomous differential equation? Justify your answer in one sentence.

(b) Find the solution to the equation satisfying the initial condition $y(0) = 3$.

Question 2. Consider the differential

$$\frac{dy}{dx} = (y-1)e^x.$$

(a) Find the general solution to the equation.

(b) Find the particular solution satisfying the initial condition $y(0) = e$.

Question 3. Consider the differential

$$\frac{dy}{dt} = \cos t \cdot y^2.$$

(a) Find the general solution to the equation.

(b) Find the particular solution satisfying the initial condition $y(\frac{\pi}{2}) = 1$.

Question 4. Consider the differential equation

$$\frac{dy}{dx} = y(y-1) = f(y).$$

(a) Find all equilibria.

(b) Determine the stability of each equilibrium (you may use the stability criterion or the test point method).

(c) Draw the phase-live diagram for the differential equation in the $(y, f(y))$-plane.

(d) Graph the equilibrium solutions and solutions starting at $y(0) = 0.5$ and $y(0) = 5$ (for $t > 0$). Indicate the behavior of the solution curves as $t \to \infty$ (use the $(t, y(t))$-plane).

Question 5. Suppose the population of certain organisms follows the model

$$\frac{dN}{dt} = \frac{10N^2}{N^2+1} - 3N,$$

where N is measured in thousands.

(a) Find the equilibria.

(b) Determine the stability of equilibria using the stability criterion.

(c) Draw the phase-line diagram for the given differential equation.

(d) Graph the equilibria and solutions starting at $N(0) = \frac{1}{4}$, $N(0) = 2$ and $N(0) = 5$ (use the $(t, N(t))$-plane.

Question 6. A yam is put in a 200°C oven and heats up according to the differential equation

$$\frac{dH}{dt} = \alpha(200 - H).$$

(a) If the yam is at 20°C when it is put in the oven, solve the differential equation. (Your answer should include the constant α.)

(b) Find α using the fact that after 30 min the temperature of the yam is 120°C.

(c) Using the values from part (a) and (b), sketch the graph of the solution $H(t)$.